Measuring lengths in inches

Grade 1 Measurement Worksheet

Using the ruler, measure the following pairs of scissors and circle the longest one.

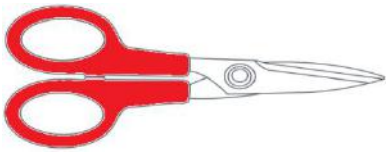

_____ inches

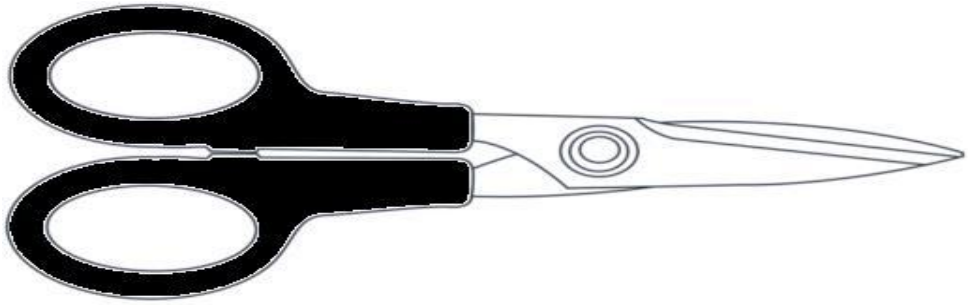

_____ inches

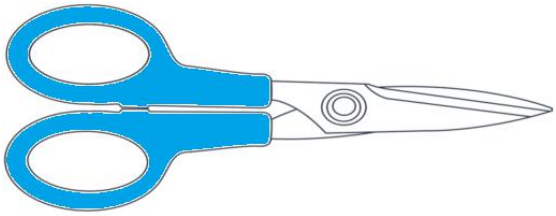

_____ inches

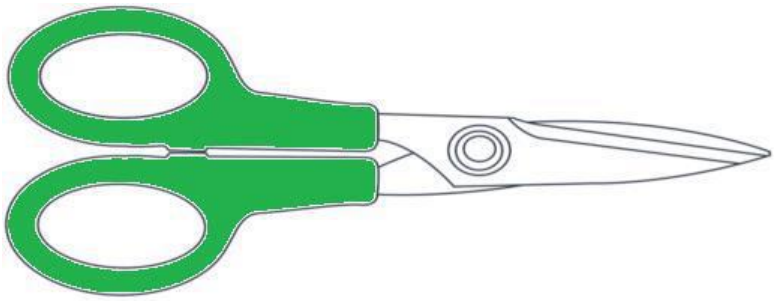

_____ inches

---------- Cut along this line ----------

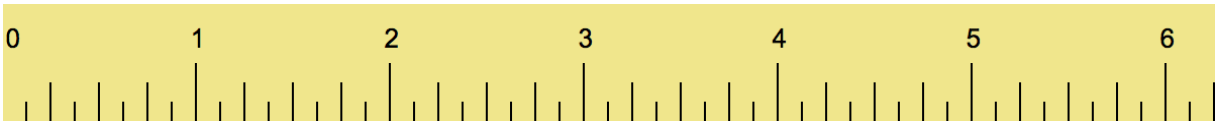

Answers

Red:	2 inches
Black:	5 inches
Blue:	3 inches
Green:	4 inches

Longest pair – black