ME 130 Applied Engineering Analysis

Chapter 3

Application of First Order Differential Equations in Mechanical Engineering Analysis

Tai-Ran Hsu, Professor
Department of Mechanical and Aerospace Engineering
San Jose State University
San Jose, California, USA

Chapter Outlines

- Review solution method of first order ordinary differential equations

- Applications in fluid dynamics
  - Design of containers and funnels

- Applications in heat conduction analysis
  - Design of heat spreaders in microelectronics

- Applications in combined heat conduction and convection
  - Design of heating and cooling chambers

- Applications in rigid-body dynamic analysis

Part 1
Review of Solution Methods for First Order Differential Equations

In "real-world," there are many physical quantities that can be represented by functions involving only one of the four variables e.g., (x, y, z, t)

Equations involving highest order derivatives of order one = 1st order differential equations

Examples:

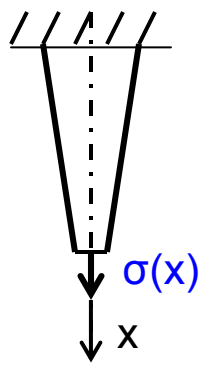

Fig. a

Function σ(x)= the stress in a uni-axial stretched tapered metal rod (Fig. a), or

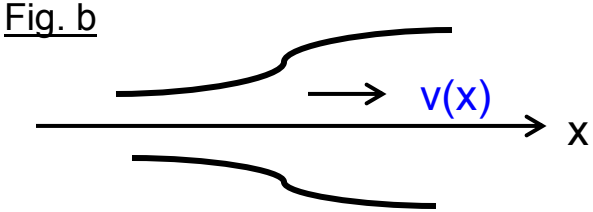

Fig. b

Function v(x)=the velocity of fluid flowing a straight channel with varying cross-section (Fig. b):

Mathematical modeling using differential equations involving these functions are classified as First Order Differential Equations

Solution Methods for First Order ODEs

A. Solution of linear, homogeneous equations (p.48):

Typical form of the equation:

$$\frac{du(x)}{dx} + p(x)u(x) = 0 \qquad (3.3)$$

The solution u(x) in Equation (3.3) is:

$$u(x) = \frac{K}{F(x)} \qquad (3.4)$$

where K = constant to be determined by given condition, and the function F(x) has the form:

$$F(x) = e^{\int p(x)dx} \qquad (3.5)$$

in which the function p(x) is given in the differential equation in Equation (3.3)

B. Solution of linear, Non-homogeneous equations (P. 50):

Typical differential equation:

$$\frac{du(x)}{dx} + p(x)u(x) = g(x) \qquad (3.6)$$

The appearance of function g(x) in Equation (3.6) makes the DE non-homogeneous

The solution of ODE in Equation (3.6) is similar by a little more complex than that for the homogeneous equation in (3.3):

$$u(x) = \frac{1}{F(x)} \int F(x)\, g(x)\, dx + \frac{K}{F(x)} \qquad (3.7)$$

Where function F(x) can be obtained from Equation (3.5) as:

$$F(x) = e^{\int p(x)dx}$$

Example Solve the following differential equation (p. 49):

$$\frac{du(x)}{dx} - (Sin\ x)u(x) = 0 \qquad \text{(a)}$$

with condition u(0) = 2

Solution:

By comparing terms in Equation (a) and (3.6), we have: p(x) = -sin x and g(x) = 0.

Thus by using Equation (3.7), we have the solution:

$$u(x) = \frac{K}{F(x)}$$

in which the function F(x) is: $F(x) = e^{\int p(x)dx} = e^{Cos\ x}$, leading to the solution:

$$u(x) = Ke^{-Cos\ x}$$

Since the given condition is u(0) = 2, we have: $2 = K\,e^{-Cos(0)} = K\left(e^{-1}\right) = \frac{K}{e} = \frac{K}{2.7183}$

, or K = 5.4366. Hence the solution of Equation (a) is:

$$u(x) = 5.4366\ e^{-Cos\ x}$$

<u>Example</u>: solve the following differential equation (p. 51):

$$\frac{du(x)}{dx} + 2u(x) = 2 \qquad \text{(a)}$$

with the condition: u(0) = 2 (b)

<u>Solution</u>:

By comparing the terms in Equation (a) and those in Equation (3.6), we will have: p(x) = 2 and g(x) = 2, which leads to:

$$F(x) = e^{\int p(x)dx} = e^{\int 2dx} = e^{2x}$$

By using the solution given in Equation (3.7), we have:

$$u(x) = \frac{1}{F(x)}\int F(x)\, g(x)\, dx + \frac{K}{F(x)} = \frac{1}{e^{2x}}\int \left(e^{2x}\right)(2)dx + \frac{K}{e^{2x}} = 1 + \frac{K}{e^{2x}}$$

We will use the condition given in (b) to determine the constant K:

$$u(x)\Big|_{x=0} = 2 = 1 + \frac{K}{e^{2x}}\Bigg|_{x=0} = 1 + K \rightarrow K = 1$$

Hence, the solution of Equation (a) with the condition in (b) is:

$$u(x) = 1 + \frac{1}{e^{2x}} = 1 + e^{-2x}$$

Part 2

Application of First Order Differential Equation to Fluid Mechanics Analysis

Fundamental Principles of Fluid Mechanics Analysis

Fluids - A substance with **mass** but **no** shape

- **Compressible** (Gases)
- **Non-compressible** (Liquids)

Moving of a fluid requires:

- A conduit, e.g., tubes, pipes, channels
- Driving **pressure**, or by gravitation, i.e., difference in "head"
- Fluid flows with a **velocity** v from higher pressure (or elevation) to lower pressure (or elevation)

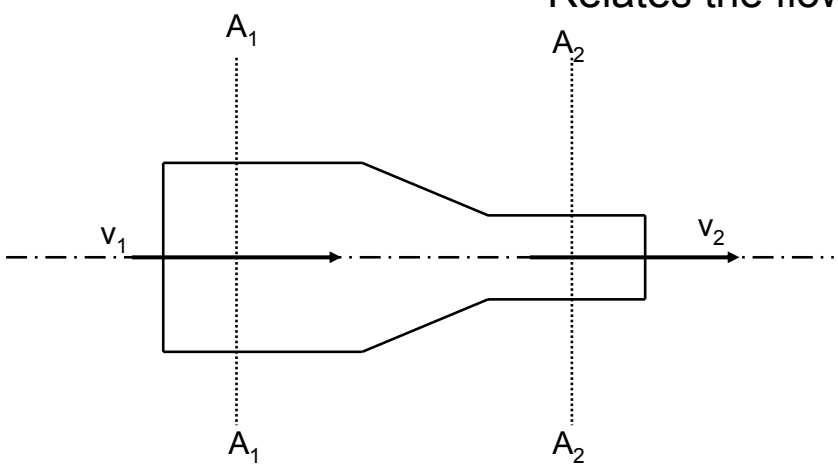

The law of continuity

-Derived from Law of conservation of mass

-Relates the flow velocity (v) and the cross-sectional area (A)

The rate of volumetric flow follows the rule:

$$q = A_1 v_1 = A_2 v_2 \qquad m^3/s$$

Terminologies in Fluid Mechanics Analysis

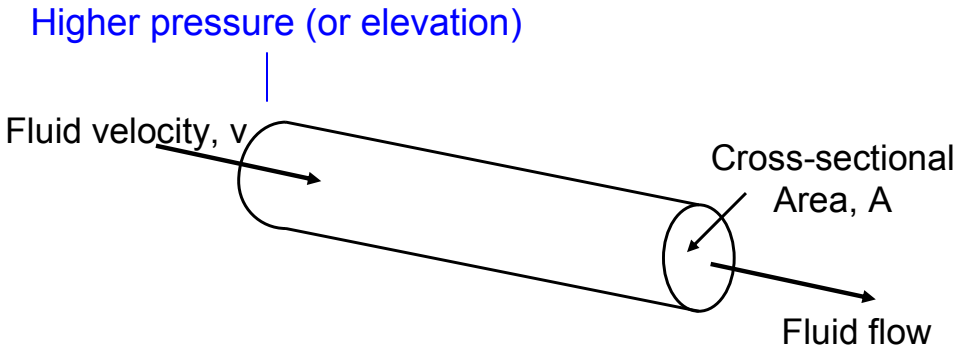

The total mass flow, $Q = \rho A v \Delta t \qquad (g)$ (3.8a)

Total mass flow rate, $\dot{Q} = \dfrac{Q}{\Delta t} = \rho A v \qquad (g/\sec)$ (3.8b)

Total volumetric flow rate, $\dot{V} = \dfrac{\dot{Q}}{\rho} = Av \qquad (m^3/\sec)$ (3.8c)

Total volumetric flow, $V = \dot{V}\Delta t = A v \Delta t \qquad (m^3)$ (3.8d)

in which ρ = mass density of fluid (g/m^3),
A = Cross-sectional area (m^2),
v = Velocity (m/s), and Δt = duration of flow (s).
The units associated with the above quantities are (g) for grams, (m) for meters and (sec) for seconds.

- In case the velocity varies with time, i.e., v = v(t):
  Then the change of volumetric flow becomes: $\Delta V = A\, v(t)\, \Delta t$, (3.8e)
  with Δt = time duration for the fluid flow

The Bernoullis Equation

(The mathematical expression of the law of physics relating the driving pressure and velocity in a moving non-compressible fluid)

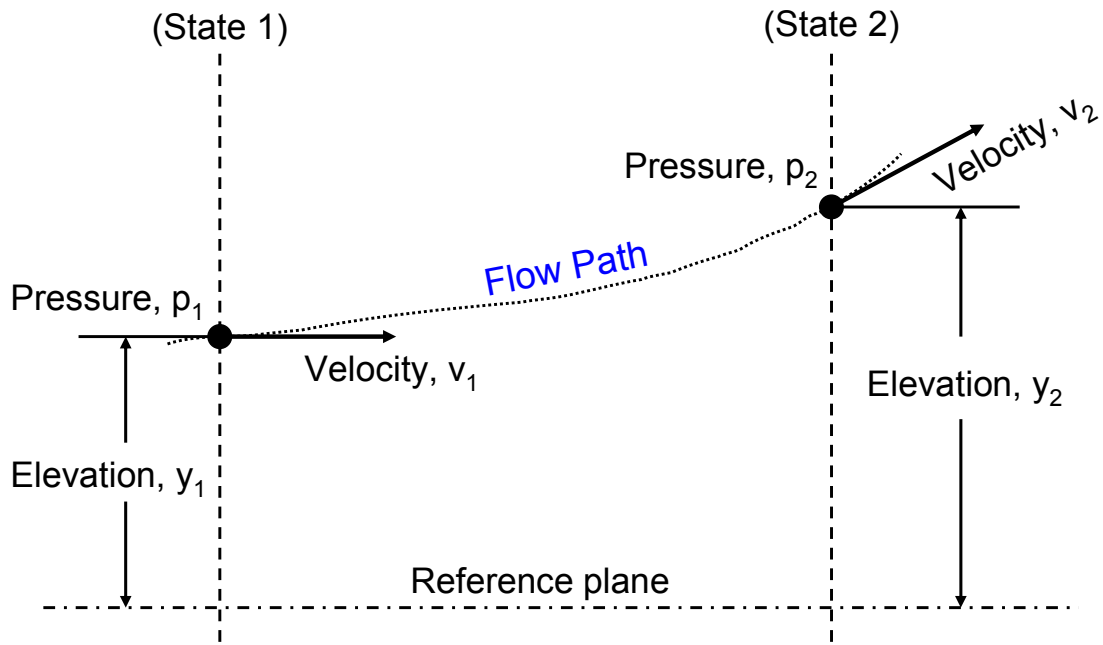

Using the Law of conservation of energy, or the First Law of Thermodynamics, for the energies of the fluid at State 1 and State 2, we can derive the following expression relating driving pressure (p) and the resultant velocity of the flow (v):

The Bernoullis Equation:

$$\frac{v_1^2}{2g} + \frac{p_1}{\rho g} + y_1 = \frac{v_2^2}{2g} + \frac{p_2}{\rho g} + y_2 \qquad (3.10)$$

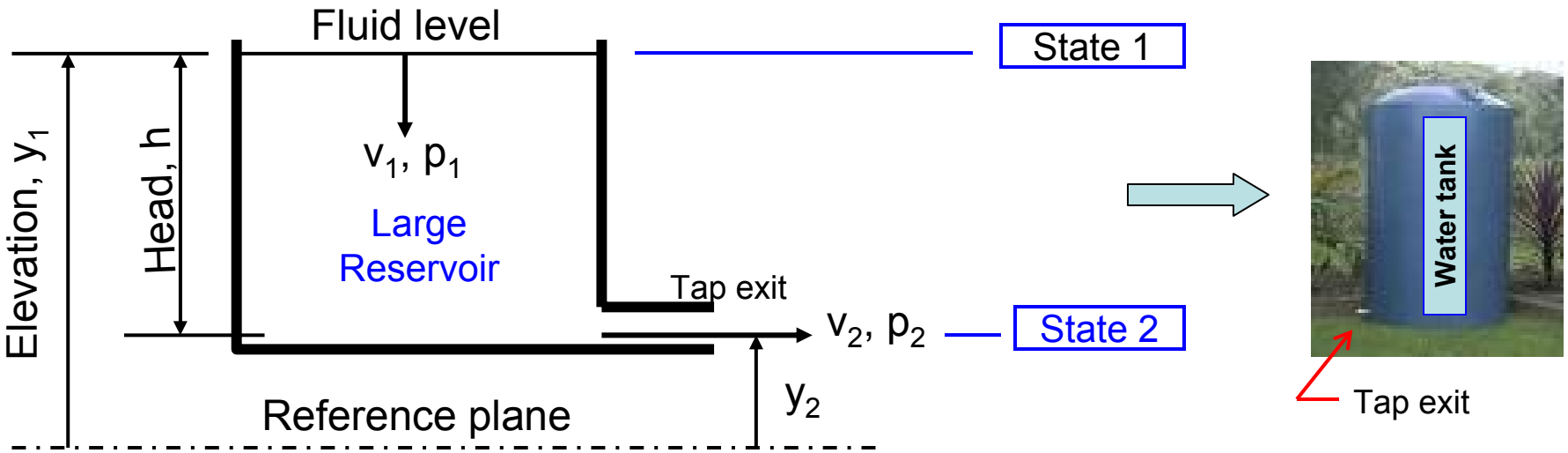

Application of Bernoullis equation in liquid (water) flow in a LARGE reservoir:

From the Bernoullis's equation, we have:

$$\frac{v_1^2 - v_2^2}{2g} + \frac{p_1 - p_2}{\rho g} + (y_1 - y_2) = 0 \qquad (3.10)$$

If the difference of elevations between State 1 and 2 is not too large, we can have: $p_1 \approx p_2$

Also, because it is a LARGE reservoir (or tank), we realize that $v_1 << v_2$, or $v_1 \approx 0$

Equation (3.10) can be reduced to the form: $-\frac{v_2^2}{2g} + 0 + h = 0 \qquad with\ h = y_1 - y_2$

from which, we may express the **exit velocity** of the liquid at the tap to be:

$$v_2 = \sqrt{2gh} \qquad (3.11)$$

Application of 1st Order DE in Drainage of a Water Tank

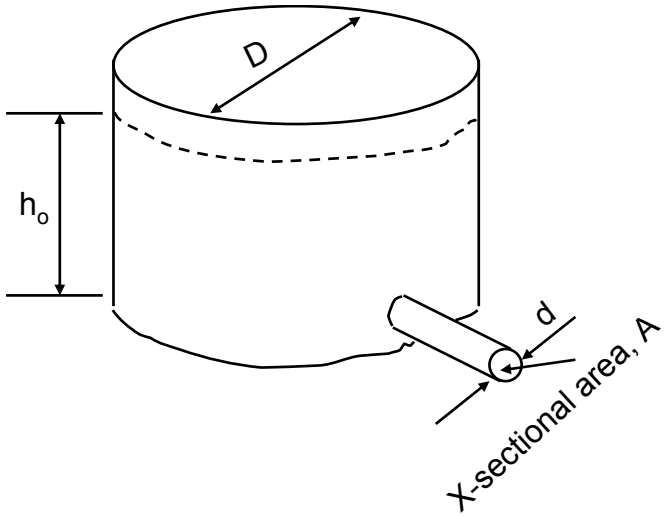

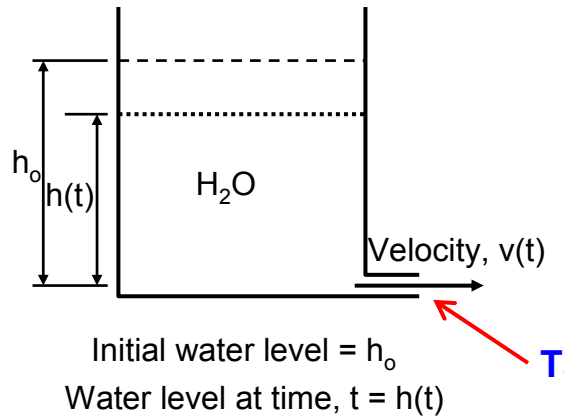

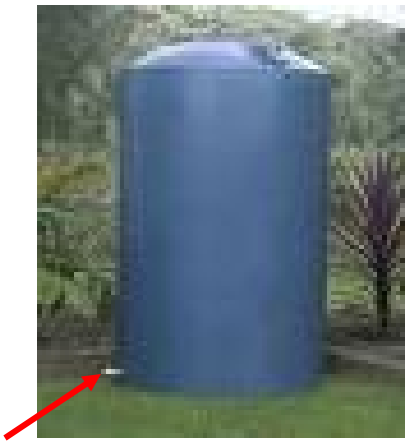

Use the **law of conservation of mass**:

The total volume of water leaving the tank during Δt **(ΔV_{exit})** =

The total volume of water supplied by the tank during Δt **(ΔV_{tank})**

We have from Equation (3.8e): $\Delta V = A\, v(t)\, \Delta t$, in which $v(t)$ is the velocity of moving fluid

Thus, the volume of water leaving the tap exit is:

$$\Delta V_{exit} = A\, v(t)\, \Delta t = \left(\frac{\pi d^2}{4}\right)\sqrt{2g\, h(t)}\, \Delta t \qquad \text{(a)}$$

with $v(t) = \sqrt{2g\, h(t)}$ Given in Equation (3.11)

Next, we need to formulate the water supplied by the tank, $\Delta \mathbf{V}_{\mathbf{tank}}$:

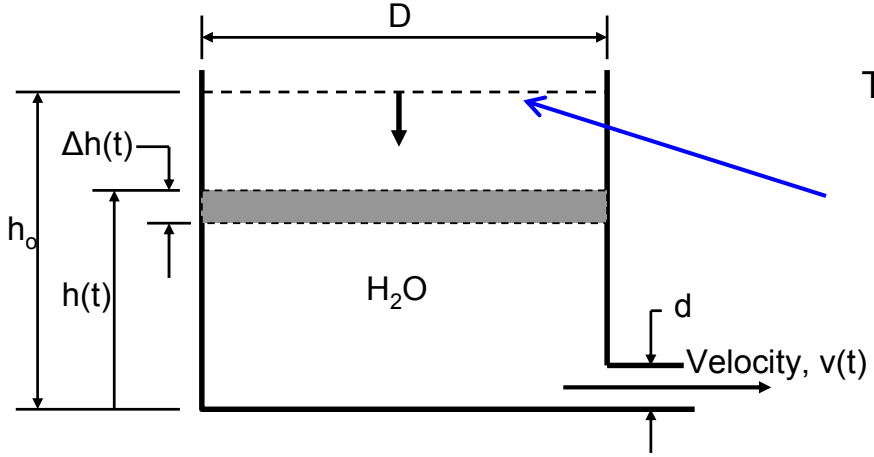

The initial water level in the tank is h_o

The water level keeps dropping after the tap exit is opened, and the reduction of Water level is CONTINUOUS

Let the water level at time t be h(t)

We let $\Delta h(t)$ = amount of drop of water level during time increment Δt

Then, the volume of water LOSS in the tank is: $\Delta V_{\tan k} = -\dfrac{\pi D^2}{4}\Delta h(t)$ (b)

(**Caution:** a "**-**" sign is given to ΔV_{tank} b/c of the LOSS of water volume during Δt)

The total volume of water leaving the tank during Δt ($\Delta \mathbf{V}_{\mathbf{exit}}$) in Equation (a) =
The total volume of water supplied by the tank during Δt ($\Delta \mathbf{V}_{\mathbf{tank}}$) in Equation (b):

Equation (a): Equation (b):

$$\frac{\pi d^2}{4}\sqrt{2g\,h(t)}\,\Delta t = -\frac{\pi D^2}{4}\Delta h(t) \qquad \text{(c)}$$

By re-arranging the above:

$$\frac{\Delta h(t)}{\Delta t} = -\left[h(t)\right]^{1/2}\left(\frac{d^2}{D^2}\right)\sqrt{2g} \qquad \text{(d)}$$

If the process of draining is indeed CONTINUOUS, i.e., $\Delta t \rightarrow 0$, we will have Equation (d) expressed in the "differential" rather than "difference" form as follows:

$$\frac{dh(t)}{dt} = -\sqrt{2g}\left(\frac{d^2}{D^2}\right)\sqrt{h(t)} \qquad (3.13)$$

with an initial condition of $h(0) = h_o$ (f)

Equation (3.13) is the 1st order differential equation for the draining of a water tank.

The solution of Equation (3.13) can be done by separating the function h(t) and the variable t by re-arranging the terms in the following way:

$$\frac{dh(t)}{\sqrt{h(t)}} = -\sqrt{2g}\left(\frac{d^2}{D^2}\right)dt$$

Upon integrating on both sides: $\int h^{-1/2}\,dh = -\sqrt{2g}\left(\frac{d^2}{D^2}\right)\int dt + c$ where c = integration constant

from which, we obtain the solution of Equation (3.13) to be: $2h^{1/2} = -\sqrt{2g}\left(\frac{d^2}{D^2}\right)t + c$

The constant $c = 2\sqrt{h_o}$ is determined from the initial condition in Equation (f).

The complete solution of Equation (3.13) with the initial condition in Equation (f) is thus:

$$h(t) = \left[-\sqrt{\frac{g}{2}}\left(\frac{d^2}{D^2}\right)t + \sqrt{h_o}\right]^2 \qquad (g)$$

The solution in Equation (g) will allow us to determine the water level in the tank at any given instant, t.

The time required to drain the tank is the time **t_e.**

Mathematically, it is expressed as **$h(t_e) = 0$:**

$$0 = \left[-\sqrt{\frac{g}{2}} \left(\frac{d^2}{D^2} \right) t_e + \sqrt{h_o} \right]^2$$

We may solve for t_e from the above expression to be:

$$t_e = \frac{D^2}{d^2} \sqrt{\frac{2h_o}{g}} \qquad s$$

<u>Numerical example</u>:

Tank diameter, D = 12” = 1 ft.
Drain pipe diameter, d = 1” = 1/12 ft.
Initial water level in the tank, ho = 12” = 1 ft.
Gravitational acceleration, g = 32.2 ft/sec.
The time required to empty the tank is:

$$t_e = \left(\frac{1}{\frac{1}{12}} \right)^2 \sqrt{\frac{2x1}{32.2}} = 35.89 \qquad \text{seconds}$$

So, now you know how to <u>determine</u> the time required to drain a ”fish tank” a “process tank” or a “swimming pool,” Or do you?

Application of 1st Order DE in Drainage of Tapered Funnels

Tapered funnels are common piece of equipment used in many process plants, e.g., wine bottling

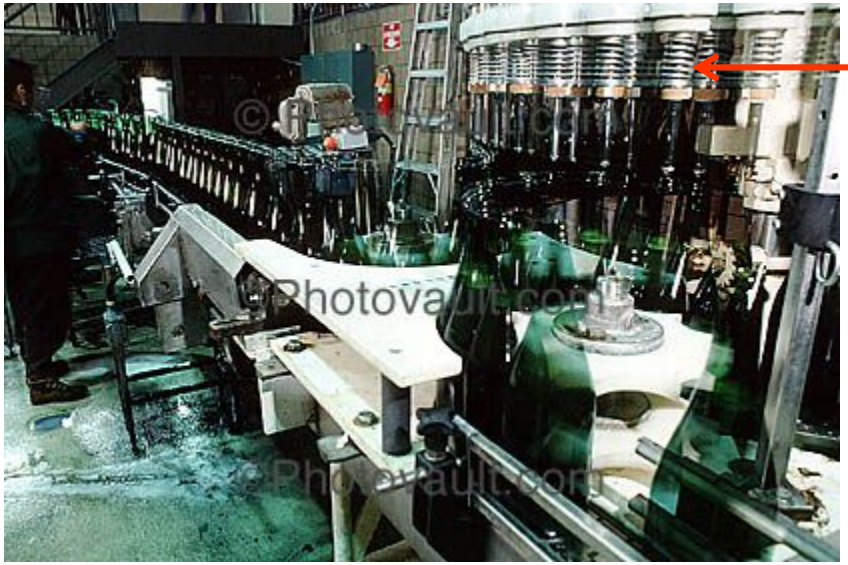

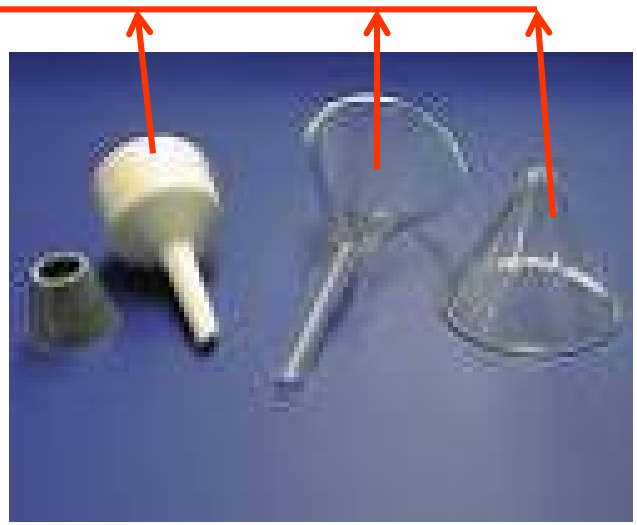

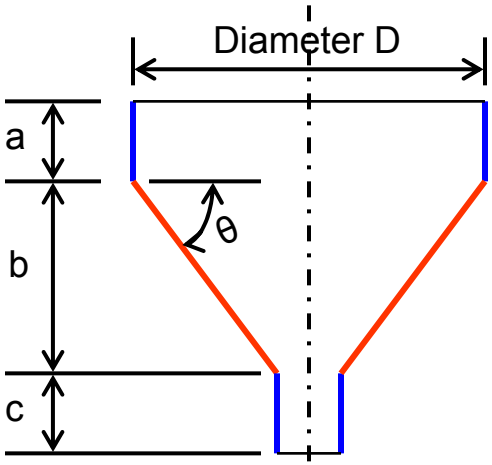

Design of tapered funnels involves the determination of configurations, i.e. the tapered angle, and the diameters and lengths of sections of the funnel for the intended liquid content.

It is also required the determination on the time required to empty the contained liquid.

Formulations on Water Level in Tapered Funnels

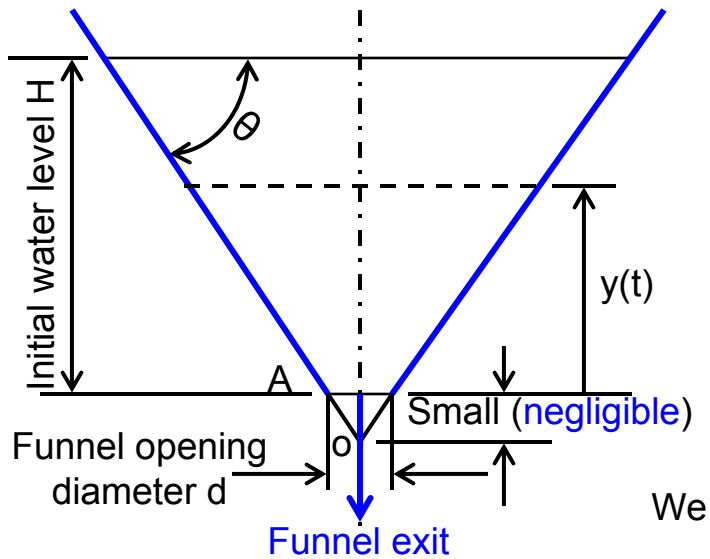

The physical solution we are seeking is the water level at given time t, y(t) after the water is let to flow from the exit of the funnel.

The "real" funnel has an outline of frustum cone with smaller circular end at "A" allowing water flow.

In the subsequent analysis, we assume the funnel has an outline shape of "right cone" with its tip at "O."

We assume the initial water level in the funnel = H

Once the funnel exit is open, and water begin to flow, the water level in the funnel at time t is represented by the function y(t).

We will use the same principle to formulate the expression for y(t) as in the straight tank:

The total volume of water leaving the tank during Δt ($\Delta \mathbf{V}_{\mathbf{exit}}$) =

The total volume of water supplied by the tank during Δt ($\Delta \mathbf{V}_{\mathbf{funnel}}$)

Determine the Instantaneous Water Level in a Tapered Funnel:

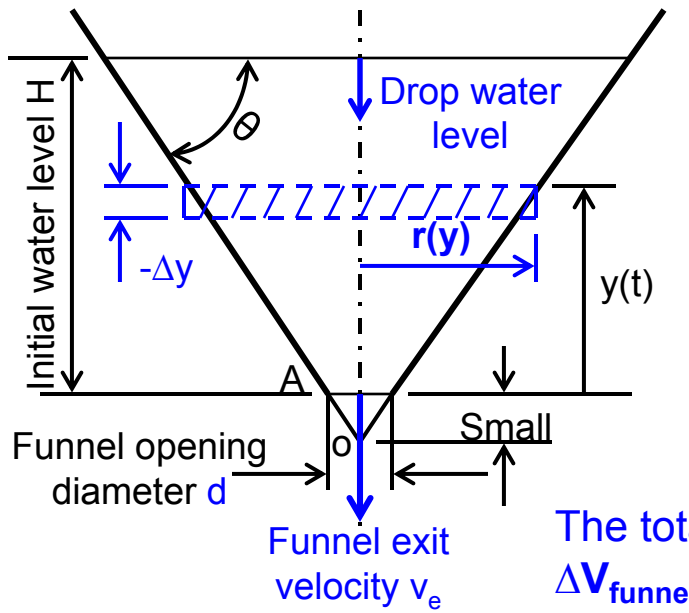

The total volume of water leaving the tank during Δt:

$$(\Delta V_{exit}) = (A_{exit})\,(v_e)\,(\Delta t)$$

But from Equation (3.11), we have the exit velocity v_e to be:

$$v_e = \sqrt{2\,g\,y(t)}$$

which leads to:

$$\Delta V_{exit} = \frac{\pi d^2}{4}\sqrt{2\,g\,y(t)}\,\Delta t \qquad \text{(a)}$$

The total volume of water supplied by the tank during Δt:

ΔV_{funnel} = volume of the cross-hatched in the diagram

$$\Delta V_{funnel} = -\,[\pi\,(r(y)^2]\,(\Delta y) \qquad \text{(b)}$$

A "-ve" sign to indicate decreasing ΔV_{funnel} with increasing y

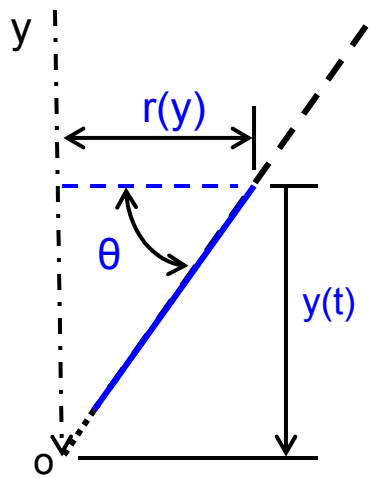

From the diagram in the left, we have:

$$r(y) = \frac{y(t)}{\tan\theta} \qquad \text{(c)}$$

Hence by equating (a) and (b) with r(y) given in (c), we have:

$$\frac{\pi d^2}{4}\sqrt{2\,g\,y(t)}\,\Delta t = -\pi\frac{[y(t)]^2}{\tan^2\theta}\Delta y \qquad \text{(d)}$$

For a CONTINUOUS variation of y(t), we have Δt→0, we will have the differential equation for y(t) as:

$$\frac{[y(t)]^{\frac{3}{2}}}{\tan^2\theta}\frac{dy(t)}{dt} = -\frac{d^2}{4}\sqrt{2g} \qquad \text{(e)}$$

Drainage of a Tapered Funnel (Section 3.4.3, p. 58):

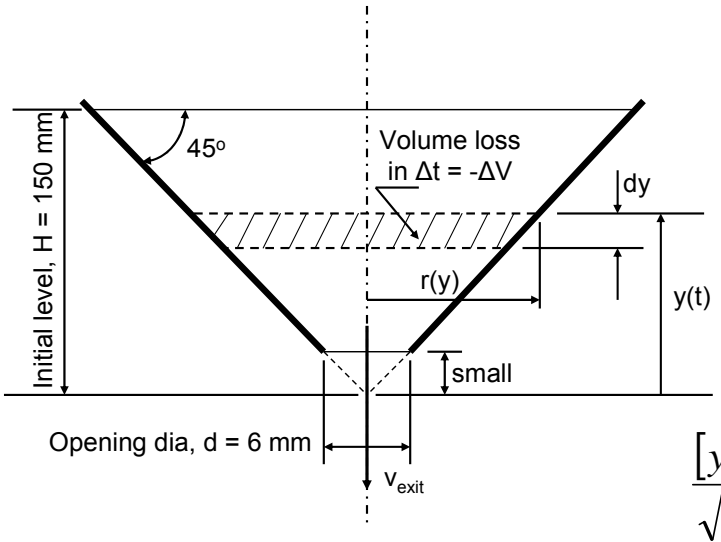

To determine the time required to empty the funnel with initial water level of 150 mm and with the dimensions shown in the figure.

- This is a special case of the derivation of a general tapered funnel with $\theta = 45^o$.
- We thus have the differential equqtion similar to Equation (e) with $\tan\theta = \tan 45^o = 1$:

$$\frac{[y(t)]^3}{\sqrt{y(t)}}\frac{dy(t)}{dt} + \frac{d^2}{4}\sqrt{2g} = 0 \qquad \text{(a)}$$

with condition: $$y(t)\big|_{t=0} = H = 150\ mm \qquad \text{(b)}$$

Equation (a) is a 1st order DE, and its solution is obtained by integrating both sides w.r.t variable t:

$$\frac{2}{5}y^{5/2} = -\frac{d^2}{4}\sqrt{2g}\,t + c \qquad \text{(c)}$$

The integration constant c is determined by using Equation (b) → $c = 2H^{5/2}/5$, which leads to the complete solution of :

$$[y(t)]^{\frac{5}{2}} = H^{\frac{5}{2}} - \frac{5d^2}{8}\sqrt{2g}\,t \qquad \text{(d)}$$

If we let time required to empty (drain) the funnel to be t_e with $y(t_e) = 0$, we will solve Equation (e) With these conditions to be:

$$t_e = \frac{8H^{5/2}}{5d^2\sqrt{2g}} \qquad \text{(e)}$$

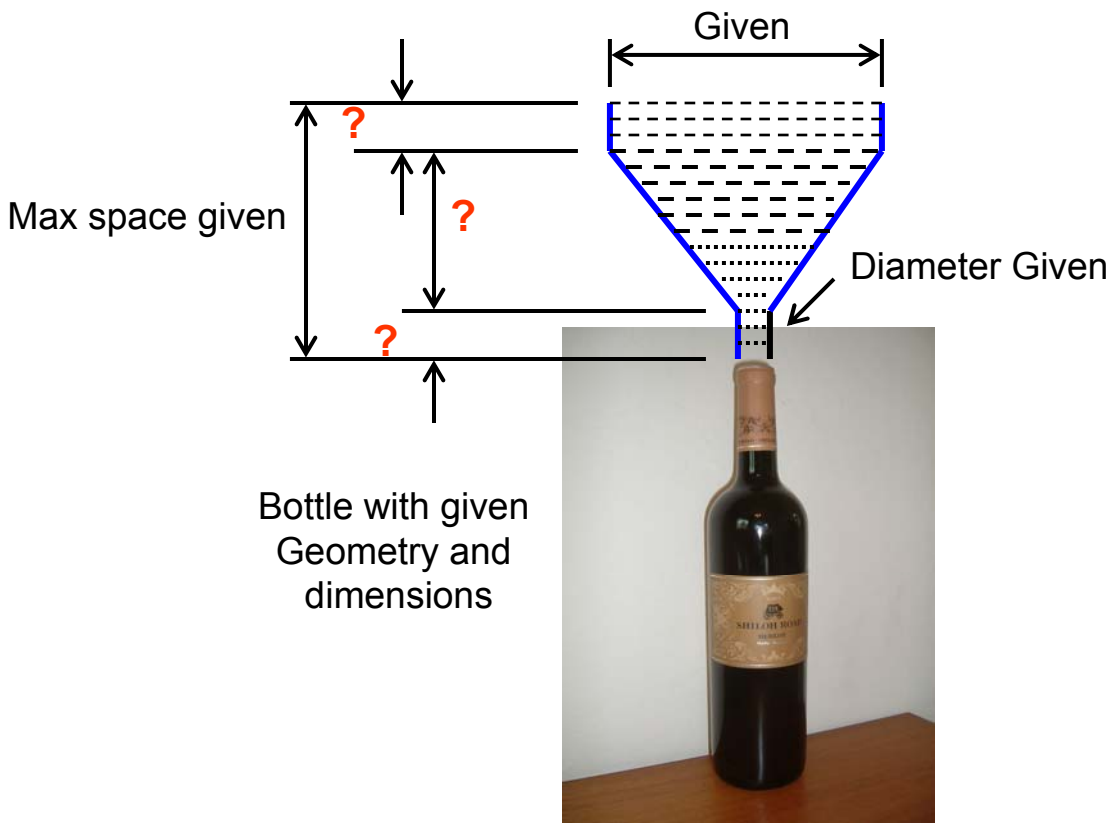

Example on the drainage of a funnel in a winery: To design a funnel that will fill a wine bottle

Design objective: To provide SHORTEST time in draining the funnel for fastest bottling process

Refer to Problem 3.15 on p. 77

Part 3

Applications of First Order Differential Equations to Heat Transfer Analysis

The Three Modes of Heat Transmission:

- **Heat conduction in solids**
- **Heat convection in fluids**
- **Radiation of heat in space**

Review of Fourier Law for Heat Conduction in Solids

- Heat flows in SOLIDS by conduction
- Heat flows from the part of solid at higher temperature to the part with low temperature
  - a situation similar to water flow from higher elevation to low elevation
- Thus, there is definite relationship between heat flow (Q) and the temperature difference (ΔT) in the solid
- Relating the Q and ΔT is what the Fourier law of heat conduction is all about

Derivation of Fourier Law of Heat Conduction:

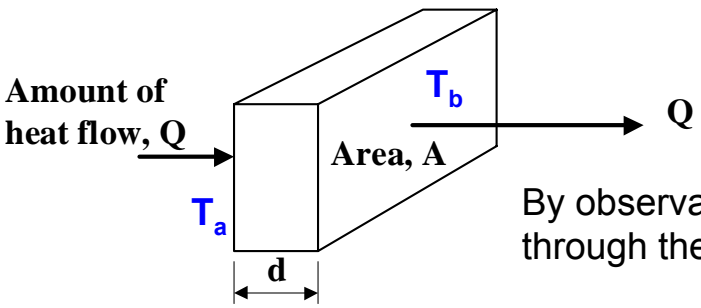

A solid slab: With the left surface maintained at temperature T_a and the right surface at T_b

Heat will flow from the left to the right surface if $T_a > T_b$

By observations, we can formulate the total amount of heat flow (**Q**) through the thickness of the slab as:

$$Q \propto \frac{A(T_a - T_b)t}{d}$$

where A = the area to which heat flows; t = time allowing heat flow; and d = the distance of heat flow

Replacing the $\propto$ sign in the above expression by an = sign and a constant k, leads to:

$$Q = k\frac{A(T_a - T_b)t}{d} \qquad (3.14)$$

The constant k in Equation (3.14) is "thermal conductivity" – treated as a property of the solid material with a unit: Btu/in-s-°F of W/m-°C

The amount of total heat flow in a solid as expressed in Equation (3.14) is useful, but make less engineering sense without specifying the area A and time t in the heat transfer process.

Consequently, the "**Heat flux**" (**q**) – a sense of the intensity of heat conduction is used more frequently in engineering analyses. From Equation (3.14), we may define the heat flux as:

$$q = \frac{Q}{At} = k\frac{(T_a - T_b)}{d} \qquad (3.15)$$

with a unit of: Btu/in^2-s, or W/cm^2

We realize Equation (3.15) is derived from a situation of heat flow through a thickness of a slab with distinct temperatures at both surfaces.

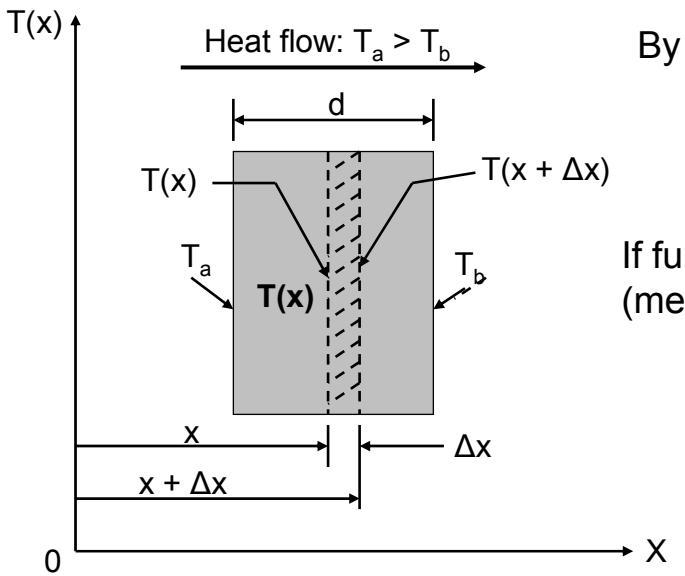

In a situation the temperature variation in the solid is CONTINUOUS, by function **T(x),** as illustrated below:

By following the expression in Equation (3.15), we will have:

$$q = k\frac{T(x) - T(x+\Delta x)}{\Delta x} = -k\frac{T(x+\Delta x) - T(x)}{\Delta x} \qquad (3.16)$$

If function T(x) is a CONTINUOUS varying function w.r.t variable x, (meaning $\Delta x \to 0$), We will have the following from Equation (3.16):

$$q(x) = \lim_{\Delta x \to 0}\left[-k\frac{T(x+\Delta x) - T(x)}{\Delta x}\right] = -k\frac{dT(x)}{dx} \qquad (3.17)$$

Equation (3.17) is the mathematical expression of Fourier Law of Heat Conduction in the x-direction

Example 3.7

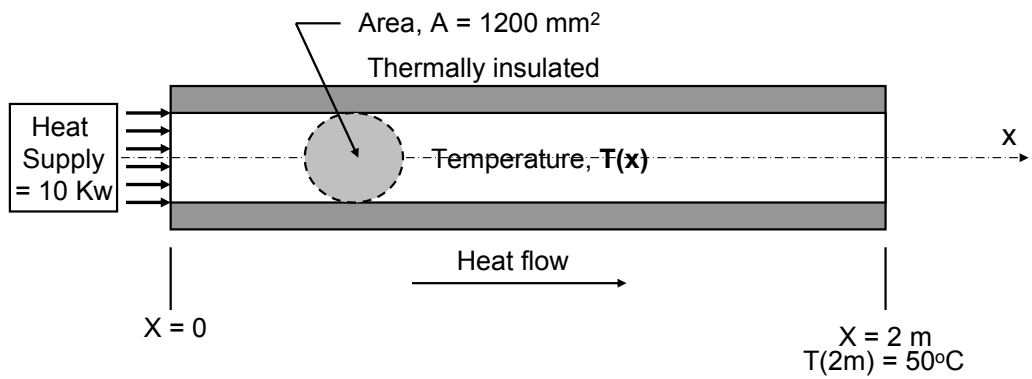

(p. 63):

A metal rod has a cross-sectional area 1200 mm^2 and 2m in length. It is thermally insulated in its circumference, with one end being in contact with a heat source supplying heat at 10 kW, and the other end maintained at 50°C. Determine the temperature distribution in the rod, if the thermal conductivity of the rod material is k = 100 kW/m-^{o}C.

Solution:

The total heat flow Q per unit time t (Q/t) in the rod is given by the heat source to the left end, i.e. 10 kW.

Because heat flux is q = Q/(At) as shown in Equation (3.15), we have (Q/t) = qA = 10 kW

But the Fourier Law of heat conduction requires $q(x) = -k\dfrac{dT(x)}{dx}$ as in Equation (3.17), we thus have:

$$Q = qA = -kA\frac{dT(x)}{dx} \quad \Rightarrow \quad \frac{dT(x)}{dx} = -\frac{Q}{kA} = -\frac{10}{100(1200x10^{-6})} = -83.33 \ {}^oC/m \qquad \text{(a)}$$

Expression in (a) is a 1st order differential equation, and its solution is: T(x) = -83.33x + c (b)

If we use the condition: T(2) = 50°C, we will find c = 216.67, which leads to the complete solution:

$$T(x) = 216.67 - 83.33x$$

Heat Flux in Space

Expressions in 3-dimensional form

- Heat flows in the direction of decreasing temperature in a solid
- In solids with temperature variations in all direction, heat will flow in ALL directions
- So, in general, there can be 3-dimensional heat flow in solids
- This leads to 3-dimensional formulation of heat flux

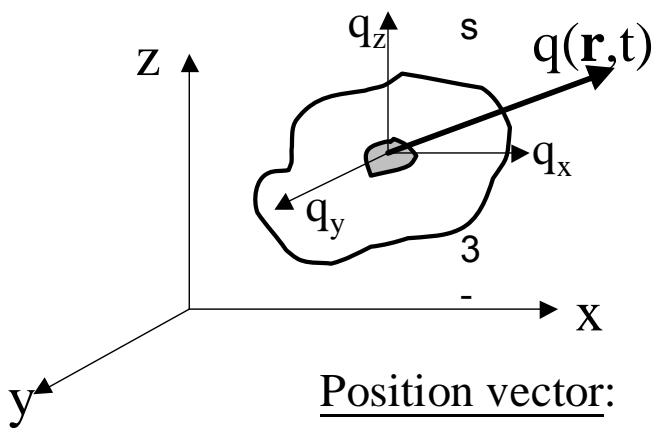

- Heat flux **q**(**r**,t) is a vectorial quantity, with **r** = position vector, representing (x, y, z)

Position vector:

r: (x,y,z)

The magnitude of vector **q**(**r**,t) is:

$$q(x,y,z,t) = \sqrt{q_x^2 + q_y^2 + q_z^2} \qquad (3.21)$$

with the components along respective x-, y- and z-coordinates:

$$q_x = -k_x \frac{\partial T(x,y,z,t)}{\partial x}$$

$$q_y = -k_y \frac{\partial T(x,y,z,t)}{\partial y}$$

$$q_z = -k_z \frac{\partial T(x,y,z,t)}{\partial z}$$

In general, the heat flux vector in the Fourier Law of heat conduction can be expressed as:

$$\mathbf{q}(\mathbf{r},t) = -k\nabla T(\mathbf{r},t) \qquad (3.20)$$

Heat Flux in a 2-D Plane

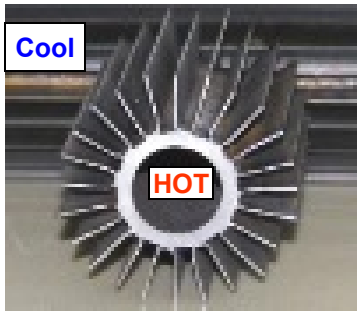

Tubes with longitudinal fins are common in many heat exchangers and boilers for effective heat exchange between the hot fluids inside the tube to cooler fluids outside:

The heat inside the tube flows along the plate-fins to the cool contacting fluid outside.

It is desirable to analyze how effective heat can flow in the cross-section of the fin.

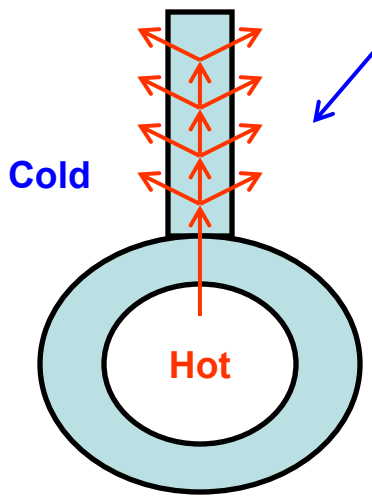

Cross-section of a tube with longitudinal fins with only one fin shown

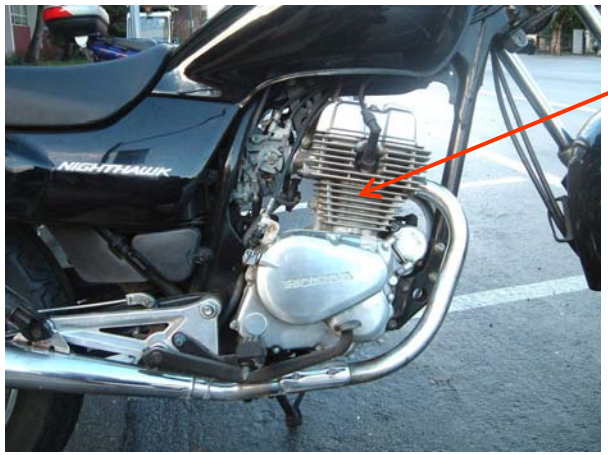

Fins are also used to conduct heat from the hot inside of an Internal combustion engine to the outside cool air in a motor cycle:

Heat Spreaders in Microelectronics Cooling

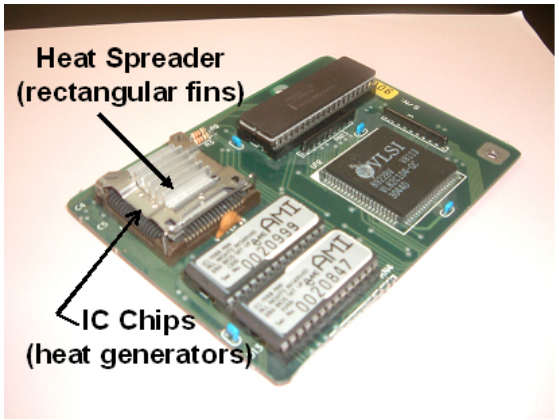

(a) A typical printed circuit board

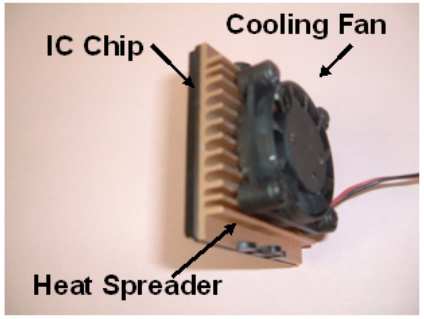

(b) Dissipation of heat in an IC chip

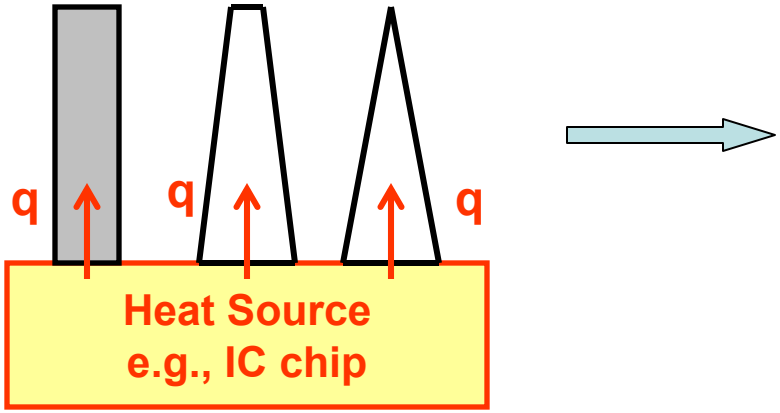

Heat spreader of common cross-sections

Heat flow in a 2-dimensional plane, by Fourier Law in x-y plane

Fourier Law of Heat Conduction in 2-Dimensions

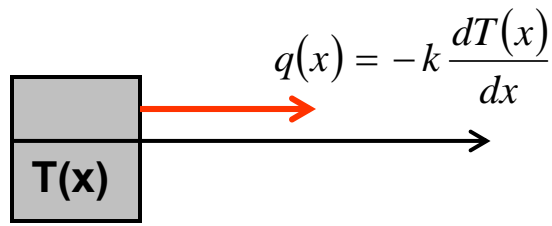

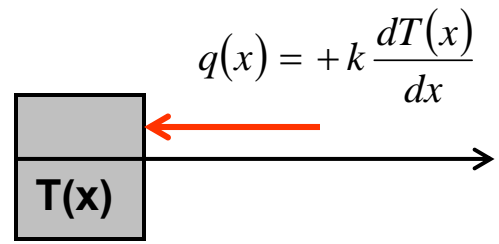

For one-dimensional heat flow:

NOTE: The sign attached to q(x) changes with change of direction of heat flow!!

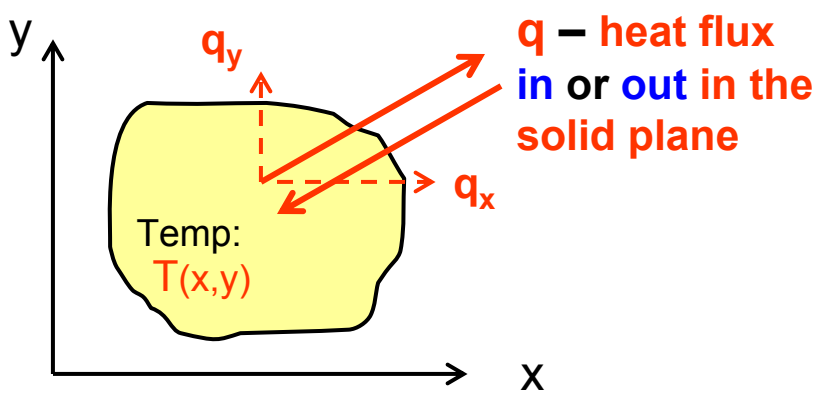

For two-dimensional heat flow:

q – heat flux in or out in the solid plane

Change of sign in the General form of Fourier Law of Heat Conduction:

$$\mathbf{q}(\mathbf{r},t) = \pm\, k\nabla T(\mathbf{r},t)$$

Question: How to assign the CORRECT sign in heat flux??

Sign of Heat Flux

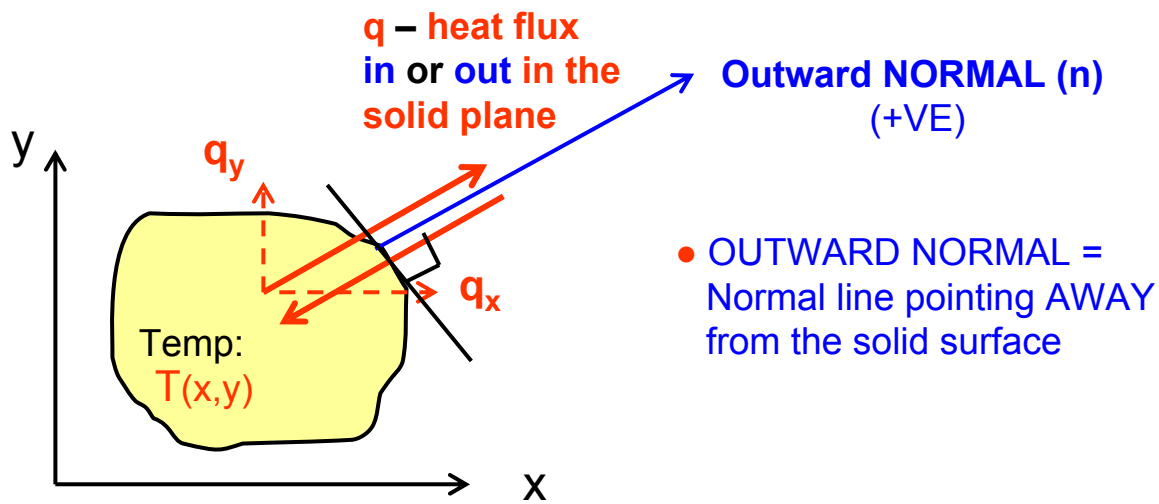

Sign of Outward Normal (n)	q along n?	Sign of q in Fourier Law
+	Yes	-
+	No	+
-	Yes	+
-	No	-

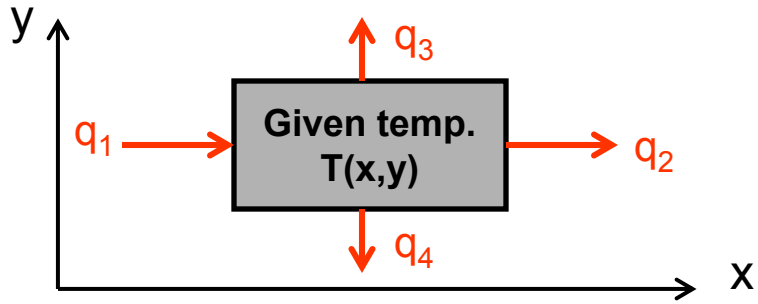

Example: Express the heat flux across the four edges of a rectangular block with correct +ve or –ve sign (p.66)

The direction of heat fluxes is prescribed. Thermal conductivity of the material k is given.

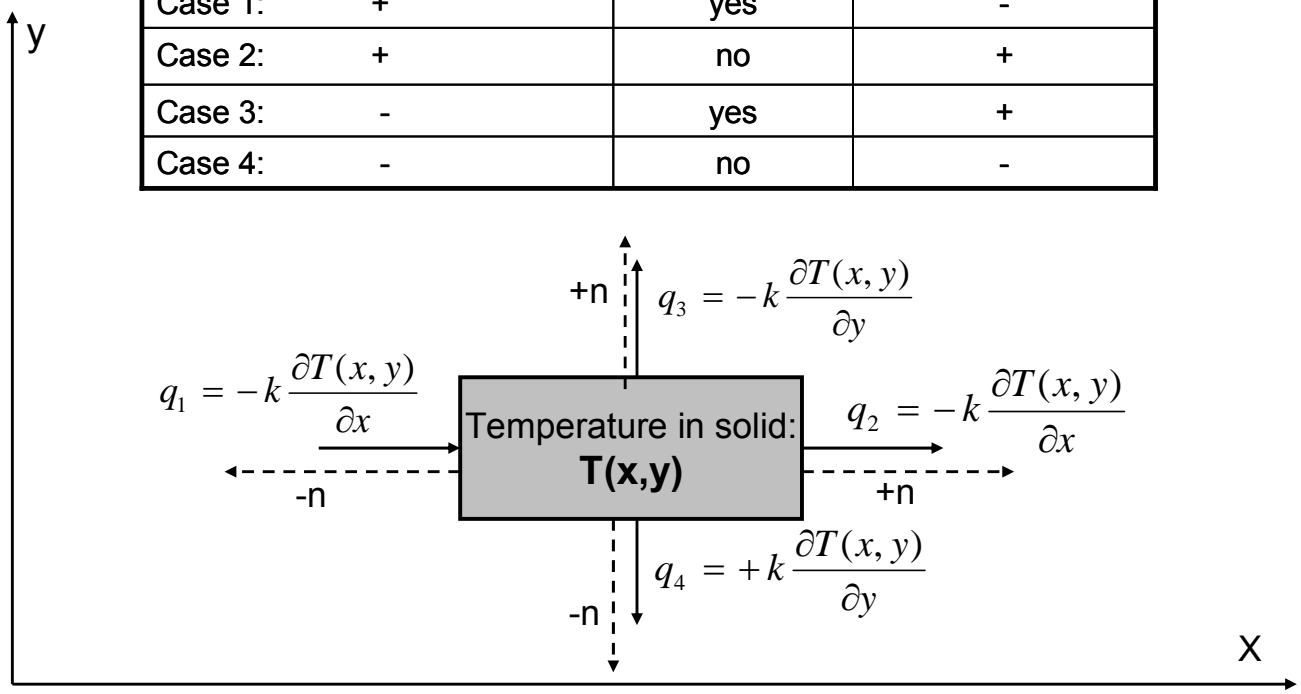

Solution:

Sign of outward normal, n	q along n?	Sign of q in Fourier law
Case 1: +	yes	-
Case 2: +	no	+
Case 3: -	yes	+
Case 4: -	no	-

Example 3.8

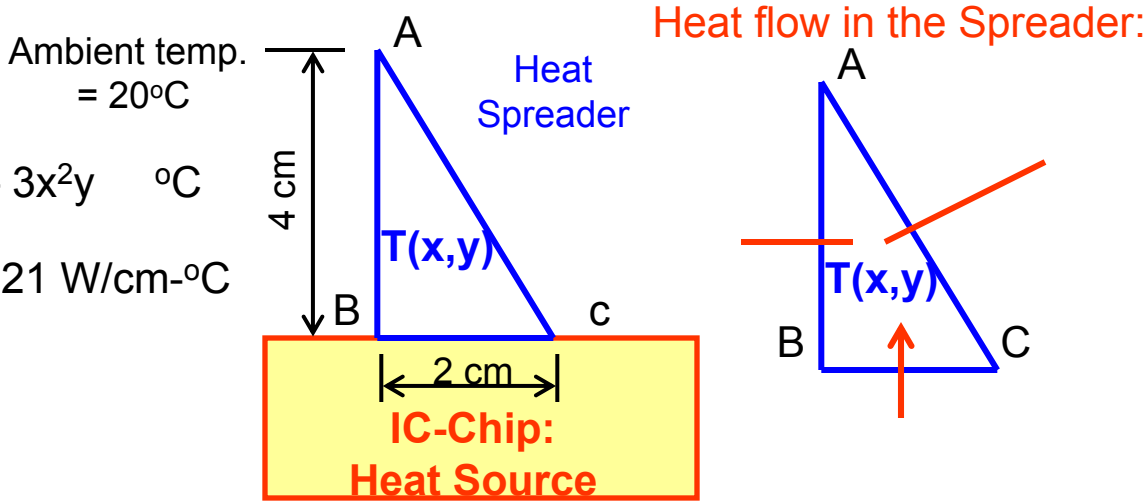

Heat fluxes leaving a heat spreader of half-triangular cross-section. (p.66)

Given: $T(x,y) = 100 + 5xy^2 - 3x^2y$ ^oC

Thermal conductivity $k = 0.021$ W/cm-^oC

Solution:

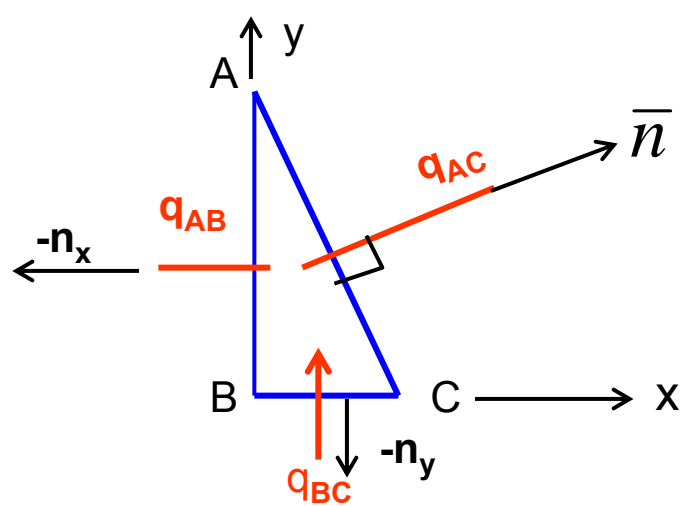

Set coordinate system and Identify outward normals:

A. Heat flux across surface BC:

The direction of heat flow is known (from heat source to the spreader)

-ve n $\longrightarrow$ Case 3 or 4; q_{BC} is not along n $\longrightarrow$ Case 4 with –ve sign

$$q_{bc} = -k\left.\frac{\partial T(x,y)}{\partial y}\right|_{y=0} = -0.021\left.\frac{\partial(100+5xy^2-3x^2y)}{\partial y}\right|_{y=0} = -0.021(10xy-3x^2)\Big|_{y=0} = 0.063x^2 \ w/cm^2$$

B. Heat flux across surface AB:

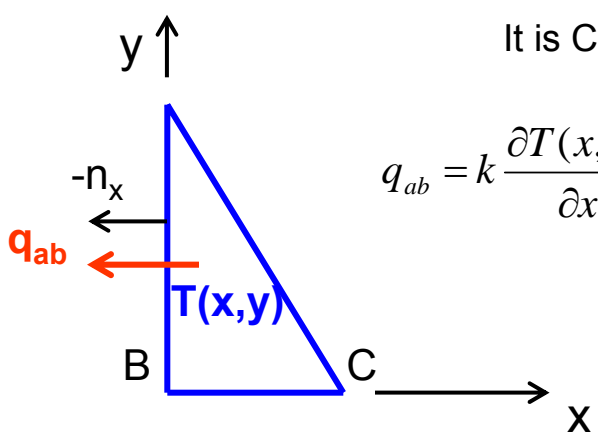

We need to verify the direction of heat flow across this surface first::
Checking the temperature at the two terminal points of the Edge AB:

At Point B (x = 0 and y = 0) the corresponding temperature is:

$$(100+5xy^2-3x^2y)\Big|_{\substack{x=0\\y=0}} = 100^o C > 20^o C, \ the \ ambient \ temperature$$

The same temperature at terminal A
So, heat flows from the spreader to the surrounding.

It is Case 3 in Fourier law, we thus have:

$$q_{ab} = k\left.\frac{\partial T(x,y)}{\partial x}\right|_{x=0} = 0.021\left.\frac{\partial(100+5xy^2-3x^2y)}{\partial x}\right|_{x=0} = 0.105y^2 \ w/cm^2$$

C. Heat flux across surface AC:

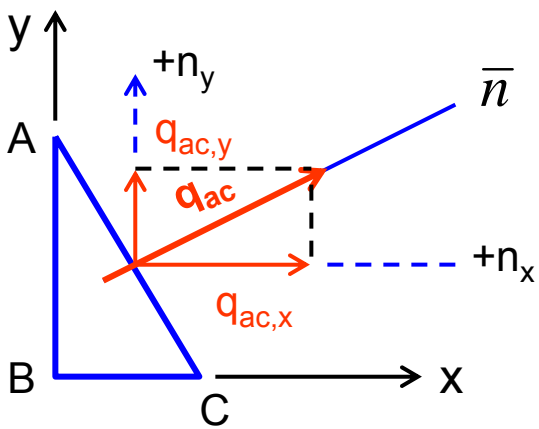

Surface AC is an inclined surface, so we have a situation as illustrated below.

Use the same technique as in Case B, we may find the temperature at both terminal A and C to be 100°C > 20°C in ambient. So heat leaves the surface AC to the ambient.

Based on the direction of the components of the heat flow and outward normal, we recognize Case 1 for both $q_{ac,x}$ and $q_{ac,y}$. Thus we have:

$$q_{ac,x} = -k\left.\frac{\partial T(x,y)}{\partial x}\right|_{\substack{x=1\\y=2}} = -0.021(5y^2 - 6xy)\Big|_{\substack{x=1\\y=2}} = -0.021(20-12) = -0.168 \quad w/cm^2$$

and

$$q_{ac,y} = -k\left.\frac{\partial T(x,y)}{\partial y}\right|_{\substack{x=1\\y=2}} = -0.021(10xy - 3x^2)\Big|_{\substack{x=1\\y=2}} = -0.021(20-3) = -0.357 \quad w/cm^2$$

The heat flux across the mid-point of surface AC at x = 1 cm and y = 2 cm is:

$$\vec{q}_{ac} = \vec{q}_{ac,x} + \vec{q}_{ac,y} = \sqrt{(-0.168)^2 + (-0.357)^2} = 0.3945 \quad w/cm^2$$

Review of Newton's Cooling Law for Heat Convection in Fluids

- Heat flow (transmission) in fluid by CONVECTION
- Heat flow from higher temperature end to low temperature end
- Motion of fluids causes heat convection
- As a rule-of-thumb, the amount of heat transmission by convection is proportional to the velocity of the moving fluid

Mathematical expression of heat convection – The Newton's Cooling Law

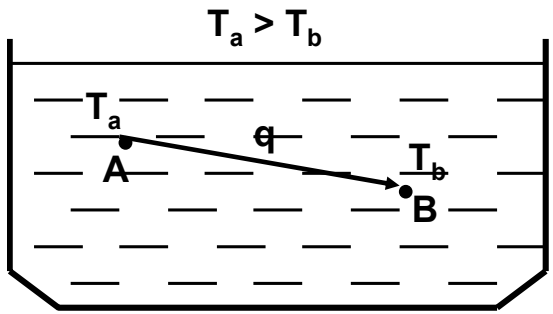

A fluid of non-uniform temperature in a container:

Heat flows from T_a to T_b with $T_a > T_b$. The heat flux between A and B can be expressed by:

$$q \propto (T_a - T_b) = h(T_a - T_b) \qquad (3.22)$$

where **h = heat transfer coefficient** ($W/m^2\text{-}^oC$)

The heat transfer coefficient h in Equation (3.22) is normally determined by empirical expression, with its values relating to the Reynolds number (Re) of the moving fluid. The Reynolds number is expressed as:

$$\mathrm{Re} = \frac{\rho L v}{\mu}$$

with ρ = mass density of the fluid; L = characteristic length of the fluid flow, e.g., the diameter of a circular pipe, or the length of a flat plate; v = velocity of the moving fluid; μ = dynamic viscosity of the fluid

Heat Transfer in Solids Submerged in Fluids

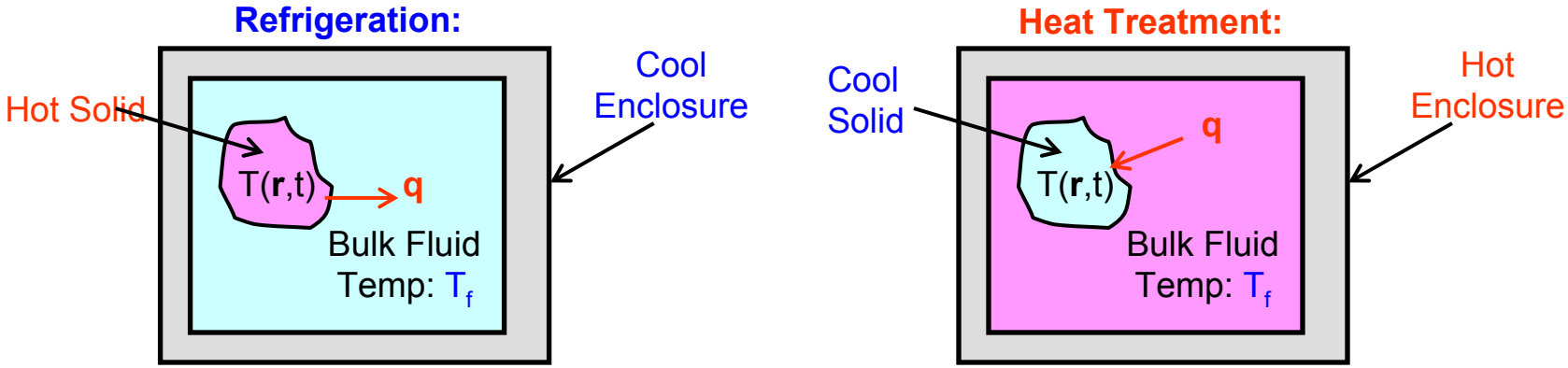

- There are numerous examples of which solids are in contact with fluids at different temperatures.

- In such cases, there is heat flow between the contacting solid and fluid.
- But the physical laws governing heat flow in solids is the Fourier Law and that in fluids by the Newton's Cooling Law

So, mathematical modeling for the contacting surface in this situation requires the use of **both** Fourier Law and Newton's Cooling Law:

Mathematical Modeling of Small Solids in Refrigeration and Heating

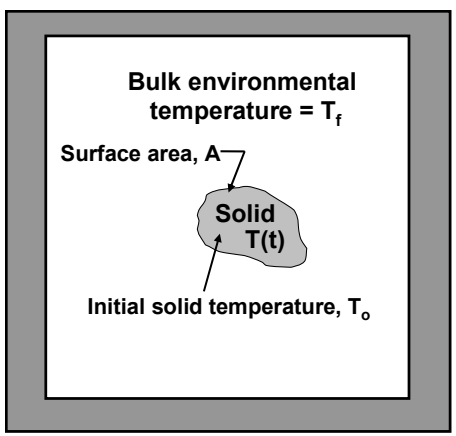

We will formulate a simplified case with assumptions on:

- the solid is initially at temperature T_o
- the solid is so small that it has uniform temperature, but its temperature varies with time t , i.e., $T = T(t)$
- the time t begins at the instant that the solid is submerged in the fluid at a different temperature T_f
- variation of temp. in the solid is attributed by the heat supplied or removed by the fluid

Derivation of Math Model for Heat Transfer in Solids Submerged in Fluids

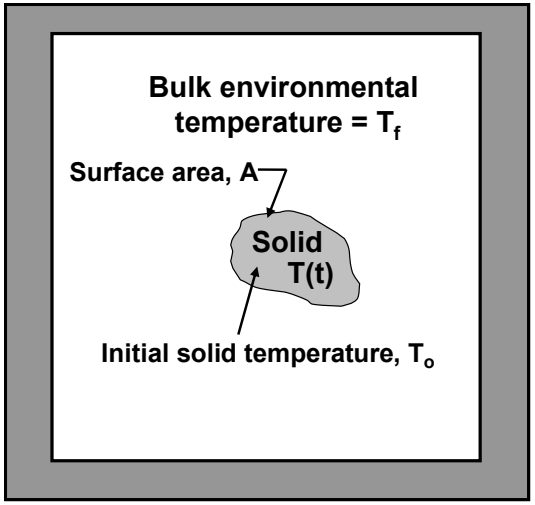

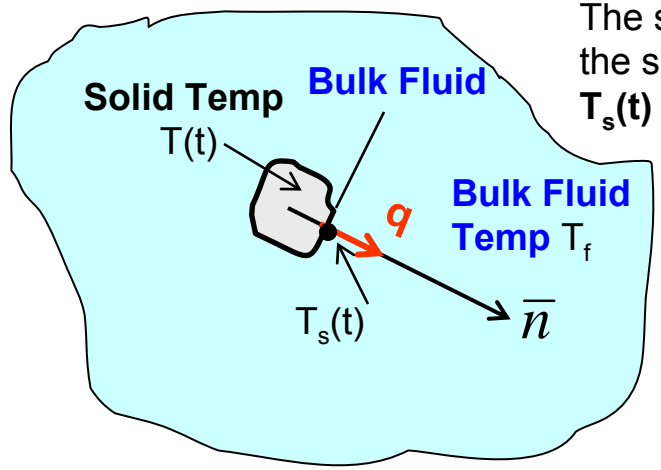

The solid is small, so the surface temperature **$T_s(t) = T(t)$**, the solid temperature

Heat flows in the fluid, when $T(t) \neq T_f$, the bulk fluid temp.

Heat flows in the fluid follows the Newton Cooling Law expressed in Equation (3.22), i.e.:

$$q = h\,[T_s(t) - T_f] = h\,[T(t) - T_f] \qquad \text{(a)}$$

where h = heat transfer coefficient between the solid and the bulk fluid

From the First Law of Thermodynamics, the heat required to produce temperature change in a solid $\Delta T(t)$ during time period Δt can be obtained by the principle:

Change in internal energy of the small solid during Δt	=	Net heat flow from the small solid to the surrounding fluid during Δt

$$-\rho c V\,\Delta T(t) = Q = q\,A_s\,\Delta t = h\,A_s[\,T(t) - T_f\,]\,\Delta t \qquad \text{(b)}$$

where ρ = mass density of the solid; c = specific heat of solid
V = volume of the solid; A_s = contacting surface between solid and bulk fluid

From Equation (b), we express the rate of temperature change in the solid to be:

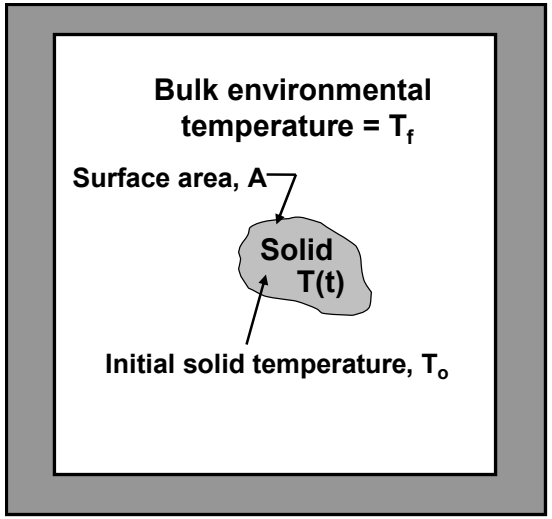

$$\frac{\Delta T(t)}{\Delta t} = -\frac{h}{\rho c V} A_s \left[T(t) - T_f \right] \qquad \text{(c)}$$

Since h , ρ, c and V on the right-hand-side of Equation (c) are constant, we may lump these three constant to let:

$$\alpha = \frac{h}{\rho c V} \qquad \text{(d)}$$

with a unit (/m^2-s)

Equation (c) is thus expressed as:

$$\frac{\Delta T(t)}{\Delta t} = -\alpha A_s \left[T(t) - T_f \right] \qquad \text{(e)}$$

Since the change of the temperature of the submerged solid T(t) is CONTINOUS with respect to time t, i.e., $\Delta t \to o$, and if we replace the contact surface area As to a generic symbol A, we can express Equation (e) in the form of a 1st order differential equation:

$$\frac{dT(t)}{dt} = -\alpha A \left[T(t) - T_f \right] \qquad \text{(3.23)}$$

with an initial condition:

$$T(t)\big|_{t=0} = T(o) = T_0 \qquad \text{(3.23a)}$$

Example 3.9:

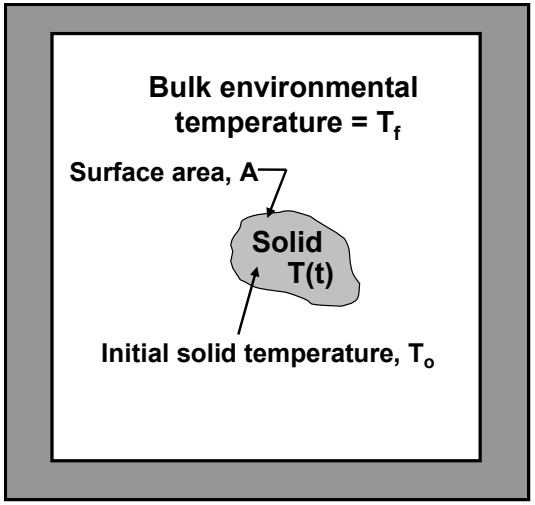

Determine the time required to cool down a solid object initially at 80°C to 8°C. It is placed in a refrigerator with its interior air maintained at 5°C. If the coefficient $\alpha = 0.002/m^2\text{-}s$ and the contact area between the solid and the cool air in the refrigerator is $A = 0.2\ m^2$.

Solution:

We have $T_o = 80°C$, $T_f = 5°C$, $\alpha = 0.002/m^2\text{-}s$ and $A = 0.2\ m^2$

Substituting the above into Equation (3.23) will lead to the following 1st order differential equation:

$$\frac{dT(t)}{dt} = -(0.002)(0.2)[T(t)-5] = -0.0004[T(t)-5] \qquad \text{(a)}$$

with the condition: $T(0) = 80°C$ (b)

Equation (a) can be re-written as:

$$\frac{dT(t)}{T(t)-5} = -0.0004\,dt \qquad \text{(c)}$$

Integrating both sides of Equation (c):

$$\int \frac{dT(t)}{T(t)-5} = -0.0004\int dt + c_1 \qquad \text{(d)}$$

Leads to the solution:

$$T(t) - 5 = e^{-0.0004t + c_1} = ce^{-0.0004t} \qquad \text{(e)}$$

The integration constant c in Equation (e) can be obtained by the condition T(0) = 80oC in Equation (b) with c = 75. consequently, the solution T(t) is:

$$T(t) = 5 + 75e^{-0.0004t} \qquad \text{(f)}$$

If t_e = required time for the solid to drop its temperature from 80°C to 8°C, we should have:

$$T(t_e) = 8 = 5 + 75e^{-0.0004t_e} \qquad \text{(g)}$$

Solve Equation (g) for t_e = 8047 s or 2.24 h

What would you do if the required time to cool down the solid is too long?

Part 4

Applications of First Order Differential Equations to Kinematic Analysis of Rigid Body Dynamics

We will demonstrate the application of 1st order differential equation in rigid body dynamics using Newton's Second Law

$$\sum F = ma$$

Rigid Body Motion Under Strong Influence of Gravitation:

There are many engineering systems that involve dynamic behavior under strong influence of gravitation. Examples such as::

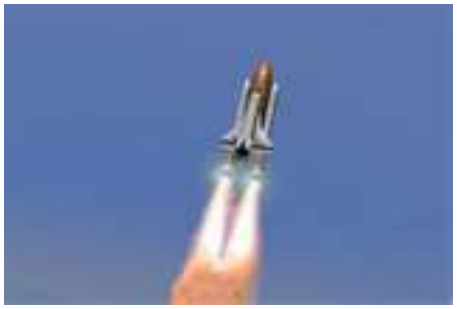

Rocket launch

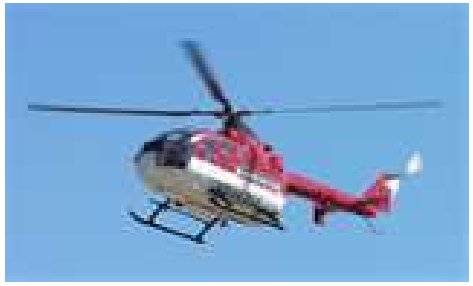

The helicopter

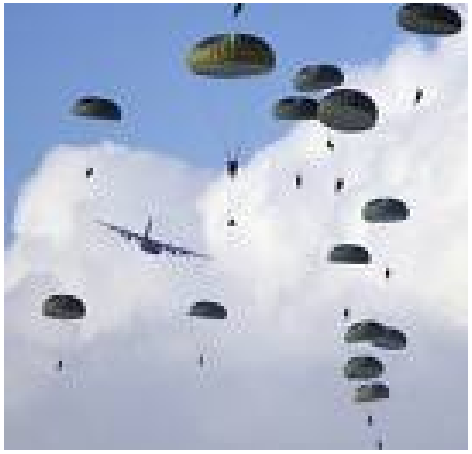

The paratroopers

A Rigid Body in Vertical Motion

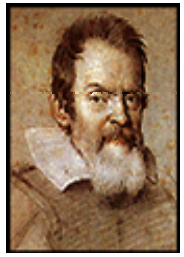

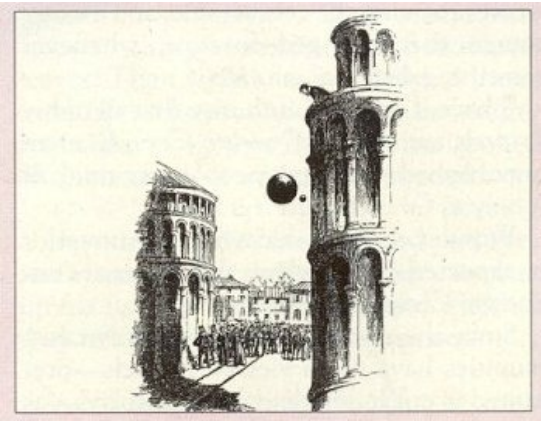

Galileo Galilei

Galileo's free-fall experiment from the leaning tower in Pisa, Italy, December 1612

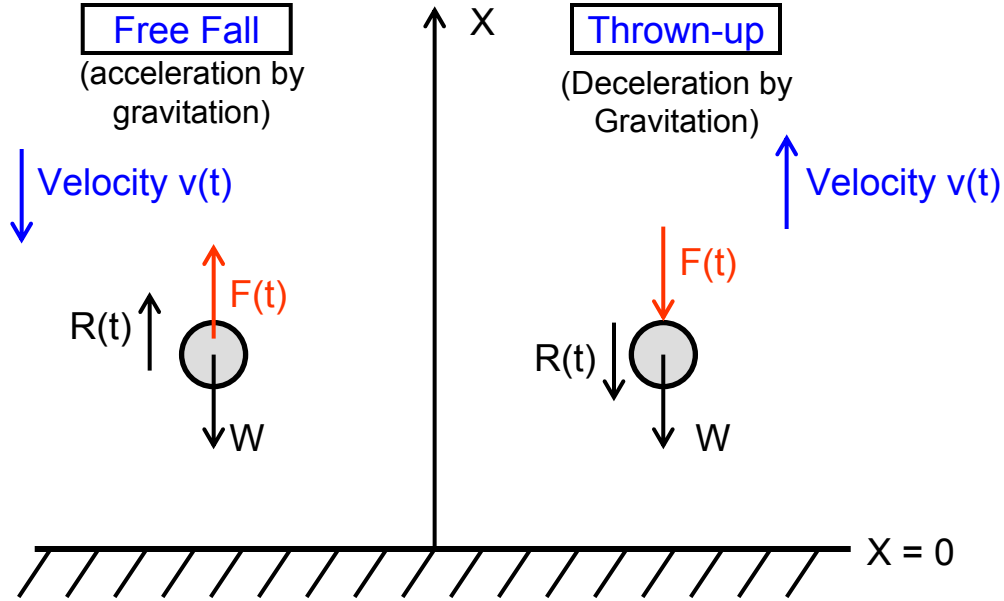

Math Modeling

Solution sought:

- The instantaneous position x(t)
- The instantaneous velocity v(t)
- The maximum height the body can reach, and the required time with initial velocity v_o in the "thrown-up" situation

These solutions can be obtained by first deriving the mathematical expression (a differential equation in this case), and solve for the solutions

By kinematics of a moving solid:

If the instantaneous position of the solid is expressed as x(t), we will have: $v(t) = \frac{dx(t)}{dt}$ to be the instantaneous velocity, and $a(t) = \frac{dv(t)}{dt}$ to be the instantaneous acceleration (or deceleration)

Derivation of Math Expression for Free-Fall of a Solid:

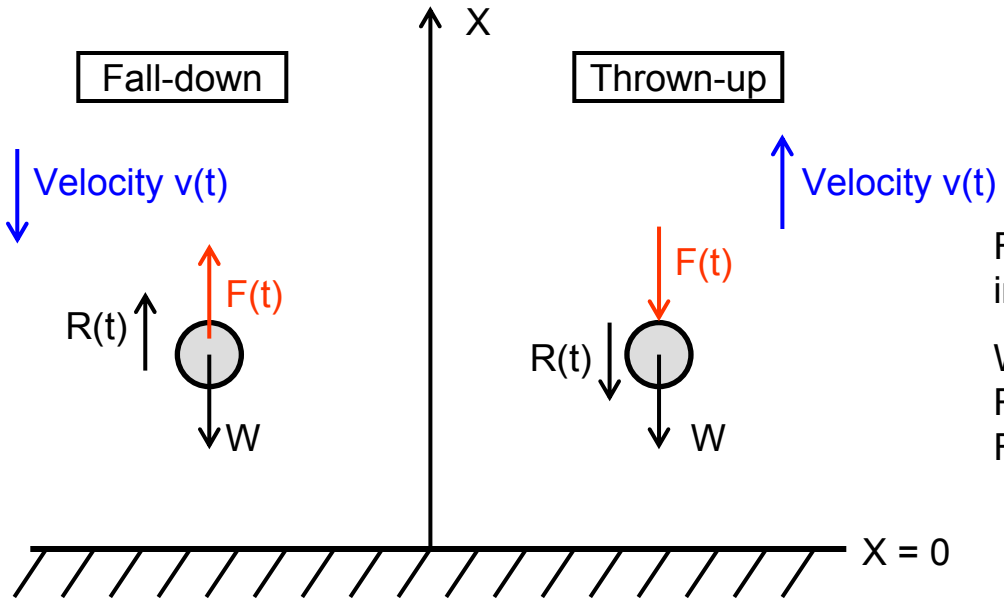

Referring to the Left-half of the diagram:

Forces acting on the falling solid at time t include:

W = the weight
R(t) = the resistance of the air on the falling solid
F(t) = the dynamic (inertia) force due to changing velocity of the fall under gravitational acceleration (g)

(1) The weight of the body, **w = mg**, in which m = mass of the body, and g = gravitational acceleration ($g = 9.81\ m/s^2$). This force always points towards the Earth.

(2) The resistance encountered by the moving body in the medium such as air, **R(t) =** c **v(t)**, in which c is the proportional constant determined by experiments and v(t) is the instantaneous velocity of the moving body. R(t) act opposite to the direction of motion.

(3) The dynamic (or inertia) force, **F(t) = ma(t)**, in which **a(t)** is the acceleration (or deceleration with a negative sign) of the solid at time t – the Newton's Second Law
One should notice that F(t) carries a sign that is opposite to the acceleration
(Tell me your personal experience??)

Case A: Free-Fall of a solid:

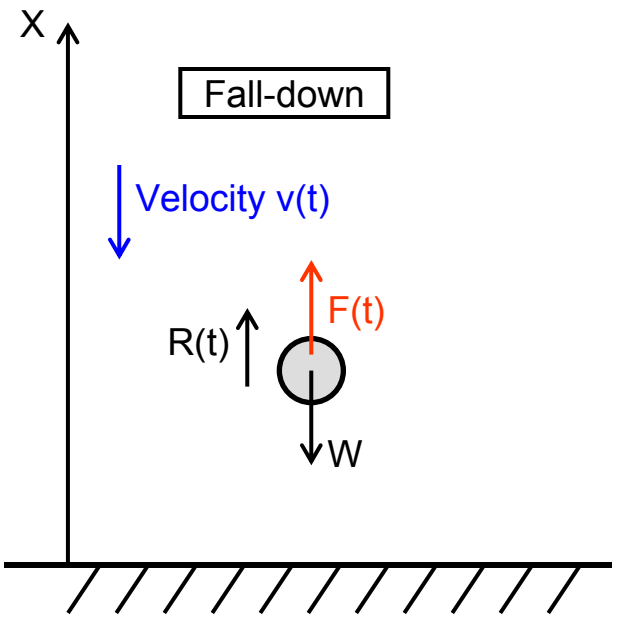

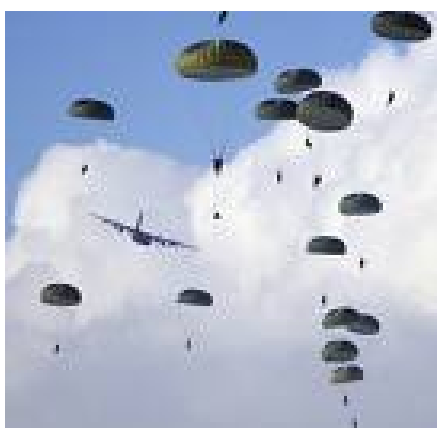

The forces acting on the falling solid should be in equilibrium at time t:

By using a sign convention of forces along +ve x-axis being +ve, we have:

$$\sum \mathbf{F}_x = 0$$

Leads to: $\sum F_x = -W + R(t) + F(t) = 0$

which yields to the following 1st order differential equation:

$$\frac{dv(t)}{dt} + \frac{c}{m} v(t) = g \qquad (3.29)$$

with an initial condition: $v(t)\big|_{t=0} = v(0) = 0$ (a)

Case B: Throw-up of a solid with initial velocity v_o:

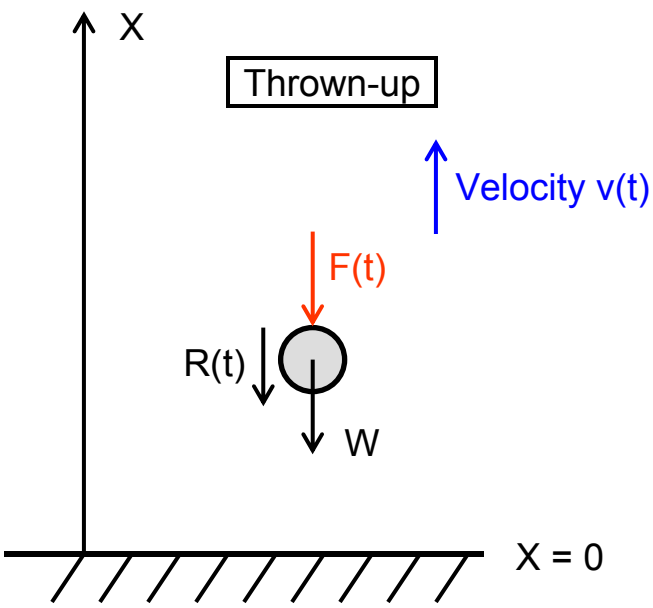

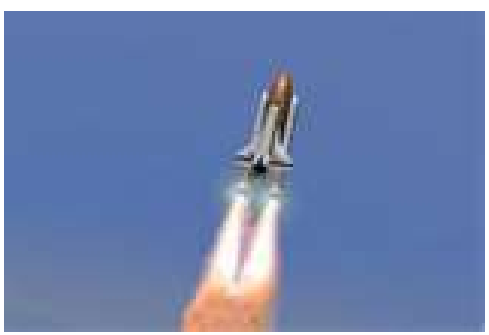

As in the case of "Free-fall," the forces acting on the Up-moving solid should be in equilibrium at time t:

By using a sign convention of forces along +ve x-axis Being +ve for the forces, we have:

$$\sum \mathbf{F}_x = 0$$

Leads to: $\sum F_x = -W - R(t) - F(t) = 0$

with W = mg, R(t) = cv(t), and $F(t) = m\,a(t) = m\dfrac{dv(t)}{dt}$

A 1st order differential equation is obtained:

$$\frac{dv(t)}{dt} + \frac{c}{m}v(t) = -g \qquad (3.25)$$

with an initial condition:

$$v(t)\big|_{t=0} = v(0) = v_o \qquad (a)$$

The solution of Equation (3.25) is obtained by comparing it with the typical 1st order differential equation in Equation (3.6) with solution in Equation (3.7):

$$\frac{dv(t)}{dt} + p(t)u(t) = g(t) \tag{3.6}$$

with a solution:

$$v(t) = \frac{1}{F(t)} \int F(t)\, g(t)\, dt + \frac{K}{F(t)} \tag{3.7}$$

The present case has:

$$F(t) = e^{\int p(t)\, dt}, \quad p(t) = \frac{c}{m} \quad and \quad g(t) = -g$$

Consequently, the solution of Equation (3.25) has the form:

$$v(t) = \frac{1}{e^{\frac{ct}{m}}} \int e^{\frac{ct}{m}} \left(-g\right) dt + \frac{K}{e^{\frac{ct}{m}}} = -\frac{mg}{c} + Ke^{-\frac{c}{m}t} \tag{3.26}$$

In which the constant K is determined by the given initial condition in Equation (a), with:

$$K = v_o + \frac{mg}{c} \tag{b}$$

The complete solution of Equation (3.25) with the substitution of K in Equation (b) into Equation (3.26):

$$v(t) = -\frac{mg}{c} + \left(v_o + \frac{mg}{c}\right) e^{-\frac{c}{m}t} \tag{3.27}$$

The instantaneous position of the rigid body at time t can be obtained by:

$$x(t) = \int_0^t v(t)dt \qquad (3.27a)$$

where the velocity function v(t) is given in Equation (3.27)

The time required for the rigid body to reach the maximum height t_m is the time at which The upward velocity of the body reduced to zero. Mathematically, it is expressed as:

$v(t_m) = 0$ in Equation (3.27):

$$v(t_m) = 0 = -\frac{mg}{c} + \left(v_o + \frac{mg}{c}\right)e^{-\frac{c}{m}t_m}$$

Solve t_m from the above equation, resulting in:

$$t_m = \frac{m}{c}\ell n\left(1 + \frac{v_o c}{mg}\right) \qquad (3.28)$$

Example 3.10

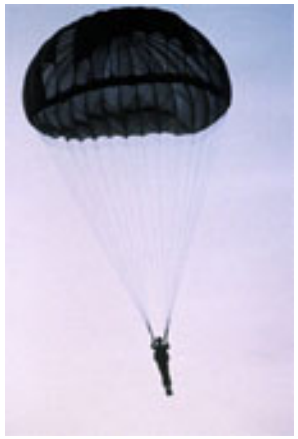

An armed paratrooper with ammunitions weighing 322 lbs jumped with initial velocity from an airplane at an attitude of 10,000 feet with negligible side wind.

Assume the air resistance R(t) the paratrooper encountered with is: $R(t)= c[V(t)]^2$ in which the coefficient c = 15. Determine:

(a) The appropriate equation for the instantaneous descending velocity of the paratrooper, and
(b) The function of the descending velocity v(t)
(c) The time required to land
(d) The impact velocity upon landing

Solution:

(a) Differential equation for the velocity v(t):

The total mass of the falling body, m = 322/32.2 = 10 slug, and the air resistance, $R(t) = cv(t) = 15[v(t)]^2$
The instantaneous descending velocity, v(t) can be obtained by using Equation (3.29) as:

$$\frac{dv(t)}{dt} + \frac{15[v(t)]^2}{10} = 32.2 \qquad \text{(a)}$$

or in another form:

$$10\frac{dv(t)}{dt} = 322 - 15[v(t)]^2 \qquad \text{(b)}$$

with the condition:

$$v(0) = o \qquad \text{(c)}$$

(b) The solution of Equation (b) with the condition in Equation (c) is:

$$v(t) = \frac{4.634(e^{13.9t} - 1)}{e^{13.9t} + 1} \qquad \text{(d)}$$

(Refer to P. 75 of the printed notes for procedure to the above solution)

(c) The descending distance of the paratrooper can be obtained by Equation (3.27a):

$$x(t) = \int_0^t v(t)\,dt = \int_0^t \frac{4.634(e^{13.9t} - 1)}{e^{13.9t} + 1}\,dt$$

The above integral is not available in math handbook, and a numerical solution by computer is required.

Once the expression of x(t) is obtained, we may solve for the tire required for the paratrooper to reach the ground from a height of 10,000 feet by letting:

$$x(t_g) = 10000$$

in which t_g is the time required to reach the ground.

Another critical solution required in this situation is the velocity of the rigid body upon landing (i.e. the **impact velocity** of the paratrooper). It can be obtained by evaluating the velocity in Equation (d) at time t_m:

$$v(t_g) = \frac{4.634(e^{13.9t_g} - 1)}{e^{13.9t_g} + 1}$$