THIRD SPACE LEARNING

# Year 6 Addition & Subtraction Practice Test

## 25 KS2 SATs Questions and Mark Scheme: Arithmetic and Reasoning

| | |
|---|---|
| **First name** | |
| **Last name** | |
| **Class** | |
| **Score** | **/ 25** |

## Instructions

You **may not** use a calculator to answer any questions in this test.

### Questions and answers

- Follow the instructions for each question.
- Work as quickly and as carefully as you can.
- If you need to do working out, you can use the space around the question.
- Do not write over any barcodes.
- For these questions, you may get a mark for showing your method.
- If you cannot do a question, **go on to the next one**.
- You can come back to it later, if you have time.
- If you finish before the end, **go back and check your work**.

### Marks

- The number under each line at the side of the page tells you the maximum number of marks for each question.

**1** Choose two numbers to complete this calculation

☐ + ☐ = 72

19 22 51 33 53

☐

**1 mark**

**2** Fill in the missing number

63 + 28 = 100 - ☐

☐

1 mark

**3** 2 483 + 5 048 =

1 mark

**4** ☐ = 78 425 - 13 214

☐

1 mark

**5** $4^2 + 8 =$

1 mark

**6** a) There were 2 408 people on board a cruise ship. At the next port, it takes on 557 more passengers, but 379 people get off. How many passengers are on board the ship now?

1 mark

b) If 658 of these passengers are children, how many adults are on board?

1 mark

**7** Each number in the addition wall is made from adding the numbers in the two boxes directly below.

E.g.

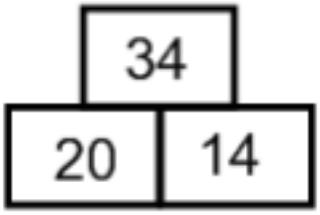


Complete this addition wall

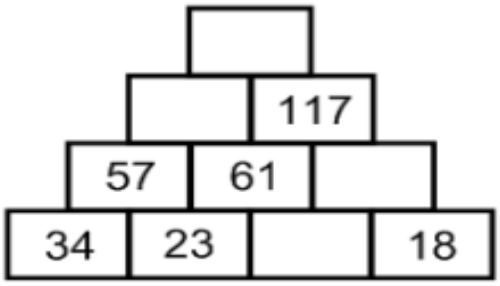


**2 marks**

**8** 8 000 000 - 10 =

1 mark

**9** Circle two numbers that have a difference of 230

340 580 250 810 120

1 mark

**10** 7.34 + 32.08 + 403.9 =

1 mark

**11** Mrs Redley spent £23 407 on a new kitchen and then spent £2 073 on her grandchildren's Christmas presents. She has £19 098 left in her bank account. How much money did she have to begin with?

1 mark

**12** A new sports car costs £105 099. After 3 years, it's value is reduced by £47, 520. How much is the car worth after 3 years?

1 mark

**13** 8 - 2.34 =

1 mark

**14** The prices in a cafe are shown in the table below

| Food item | Price |
|---|---|
| Pizza | £1.75 |
| Chips | 95p |
| Salad | £1.36 |
| Burger | £1.43 |
| Hotdog | 87p |

Jake buys a hotdog and a salad. Audrey buys a pizza and chips. How much more does Audrey spend than Jake?

**2 marks**

**15** After his birthday, Carter has 5 238 football cards having received 257 cards from his Gran and 93 cards from his brother. How many cards did Carter have before his birthday?

1 mark

**16** This table shows the number of visitors to an art gallery at different months throughout the year.

| 3 month period | Total visitors |
|---|---|
| Jan - Mar | 42 371 |
| Apr - Jun | 60 158 |
| Jul - Sept | 98 044 |
| Oct - Dec | 77 108 |

How many more visitors were there in the last half of the year than in the first half of the year?

2 marks

**17** 113.26 - 28.5 =

1 mark

**18** 7 205 415 = ☐ + 4 923 807 ☐

1 mark

**19** Fill in the missing numbers to make this calculation correct:

| | | | | | |
|---|---|---|---|---|---|
| | □ | 3 | 4 | □ | 1 |
| + | | □ | □ | 7 | 6 |
| | 2 | 5 | 7 | 5 | 7 |

□

1 mark

**20** 23 672 more people attended the Star Wars exhibition this year than last year. If 216 479 people went this year, how many people went last year?

1 mark

**21** A farmer has 42.6kg of animal feed. Each day he uses 5.75kg for his cows; 1 950g for his hens and 2 425g for his sheep. After 2 days, how much feed will he have left?

**2 marks**

**22** The post office received 1 327 401 letters in December and 864 058 letters in January. Estimate the total number of letters received in December and January?

a) Estimate the answer by rounding to the nearest 10 000 first.

1 mark

b) What is the actual total number of letters received?

1 mark

**23** The table below shows the average temperature in Antarctica at different times of the year

| Time of year | Temperature (°C) |
|---|---|
| Jan | -25 |
| Apr | -1 |
| Aug | 12 |
| Dec | -22 |

What is the difference in temperature between January and August?

1 mark

**24** Jamie has to drive 327.3 miles to Wales and then a further 186.9 miles to Devon. During his drive, he stops for a 10 minute break after 293.4 miles. How many more miles will he still need to drive to reach Devon?

1 mark

**25** Ella goes on a shopping spree and buys a handbag for £126.58; headphones for £37.25 and a pair of sunglasses. She had £200 to spend and now has the following left in her purse:

£10 £5 £2 50p 20p 5p

What did she pay for her sunglasses?

**2 marks**

The instructions and principles of this mark scheme closely follow the guidance in the 2016 national curriculum tests. We have deliberately not set a limited time for the test paper as a teacher may want to very it according to the standard individual children are working at.

The national curriculum test allows 40 minutes to complete this test.

| Q | Required answer | Mark | Acceptable answer or additional guidance | Content Domain Ref | NC strand |
|---|---|---|---|---|---|
| 1 | Circle 19 and 53 | 1m | **Do Not Accept** more than two numbers circled | 3C1 | Calculation |
| 2 | 9 | 1m | | 3C4 | Calculation |
| 3 | 7 531 | 1m | | 4C2 | Calculation |
| 4 | 65 211 | 1m | | 5C2 | Calculation |
| 5 | 24 | 1m | | 6C9 | Calculation |
| 6a | 2 586 people on board | 1m | | 5C4/6C4 | Calculation |
| 6b | 1 928 adults | 1m | | 5C4/6C4 | Calculation |
| 7 | Award two marks for all four correct answers 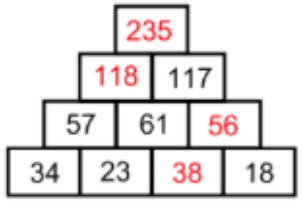  | Up to 2m | Award **One** mark for any two or three correct answers | 3C4 | Calculation |
| 8 | 7 999 990 | 1m | | 5C1/5C2 | Calculation |
| 9 | Circled 580 and 810 | 1m | **Do Not Accept** more than two numbers circled | 3C1 | Calculation |
| 10 | 443.32 | 1m | | 5F8 | Fractions |
| 11 | £44 578 | 1m | | 5C4/6C4 | Calculation |
| 12 | £57 579 | 1m | | 5C2 | Calculation |
| 13 | 5.66 | 1m | | 5F8 | Fractions |

| Q | Required answer | Mark | Acceptable answer or additional guidance | Content Domain Ref | NC strand |
|---|---|---|---|---|---|
| 14 | Award two marks for the correct answer of 47p<br><br>If answer is incorrect, award one mark for evidence of an appropriate method with no more than one arithmetic error e.g.<br><br>87 + 136 = 224 (error)<br>175 + 95 = 270<br>270 - 224 = 46p | Up to 2m | **Accept** £0.47<br>**Do Not Accept** £0.47p<br><br>Answer need not be obtained for the award of **one** mark. | 5F10/5C4 | Fractions/ Calculation |
| 15 | 4 888 cards | 1m | | 4C4 | Calculation |

| Q | Required answer | Mark | Acceptable answer or additional guidance | Content Domain Ref | NC strand |
|---|---|---|---|---|---|
| 16 | Award two marks for the correct answer of 72 623 more visitors<br><br>If answer is incorrect, award one mark for evidence of an appropriate method with no more than one arithmetic error e.g.<br><br>98044 + 77108 = 175102 (*error*)<br>42371 + 60158 = 102529 | Up to 2m | Answer need not be obtained for the award of **one** mark. | 5F10/5C4 | Fractions/ Calculation |
| | 175102 - 102529 = 72573 | 1m | | 4C4 | Calculation |
| 17 | 84.76 | 1m | | 5F8 | Fractions |
| 18 | 2 281 608 | 1m | | 5C2 | Calculation |
| 19 | $\begin{array}{r} \boxed{2}\ 3\ 4\ \boxed{8}\ 1 \\ +\ \boxed{2}\ \boxed{2}\ 7\ 6 \\ \hline 2\ 5\ 7\ 5\ 7 \end{array}$ | 1m | | 5C2 | Calculation |
| 20 | 192 807 people | 1m | | 5C4 | Calculation |

| Q | Required answer | Mark | Acceptable answer or additional guidance | Content Domain Ref | NC strand |
|---|---|---|---|---|---|
| 21 | Award two marks for the correct answer of 22.35kg left<br><br>If answer is incorrect, award one mark for evidence of an appropriate method with no more than one arithmetic error e.g.<br><br>(5.75 + 1.95 + 2.425) x 2 = 20.5 (error)<br><br>42.6 - 20.5 = 22.1kg | Up to 2m | **Accept** 2235g<br><br>Answer need not be obtained for the award of **one** mark. | 5F10/6C4 | Fractions/ Calculation |
| 22a | 2 190 000 | 1m | | 6C4 | Calculation |
| 22b | 2 191 459 letters | 1m | | 6C4 | Calculation |
| 23 | 37°C | 1m | **Do Not Accept** -37°C | 6N5 | Number |
| 24 | 220.8 miles | 1m | | 5F10 | Fractions |

| Q | Required answer | Mark | Acceptable answer or additional guidance | Content Domain Ref | NC strand |
|---|---|---|---|---|---|
| 25 | Award **two** marks for the correct answer of £18.42<br><br>If answer is incorrect, award one mark for evidence of an appropriate method with no more than one arithmetic error e.g.<br><br>£10 + £5 + £2 + 50p + 20p + 5p = £17.75<br><br>200 - 17.75 - 126.58 - 37.25 = £18.45 (error) | Up to 2m | Answer need not be obtained for the award of **one** mark. | 5F10/6C4 | Fractions/ Calculation |