Elementary Math Worksheet
3rd Grade Math Worksheet
Fractions

NAME _____

A fraction is a number that can represent part of a group.

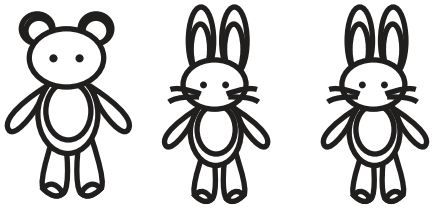

In the example below, 2 of the 3 animals are rabbits.

This is written as $\frac{2}{3}$.

What part of the group of images are shaded?
Write the fraction.

1.

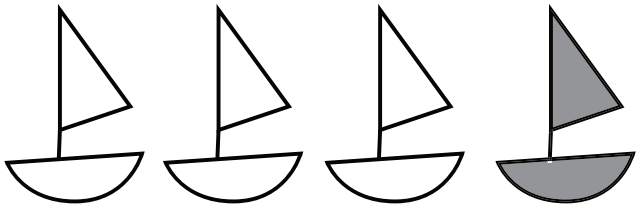

_____

2.

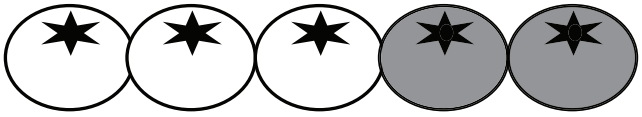

_____

3.

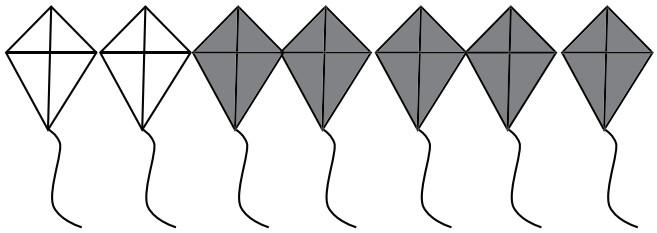

_____